edu fichas
recursos educativos

Cuaderno de actividades

ACTIVIDADES DE MATEMÁTICAS

2

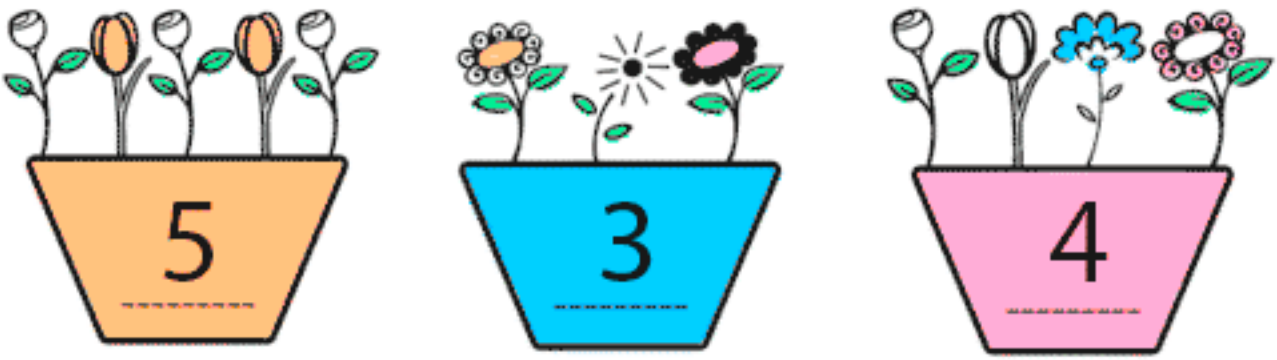

Aprender a contar

Este cuaderno es gratuíto, consigue más en www.edufichas.com

gracias

Nombre: _____

Aprender a sumar con dibujos

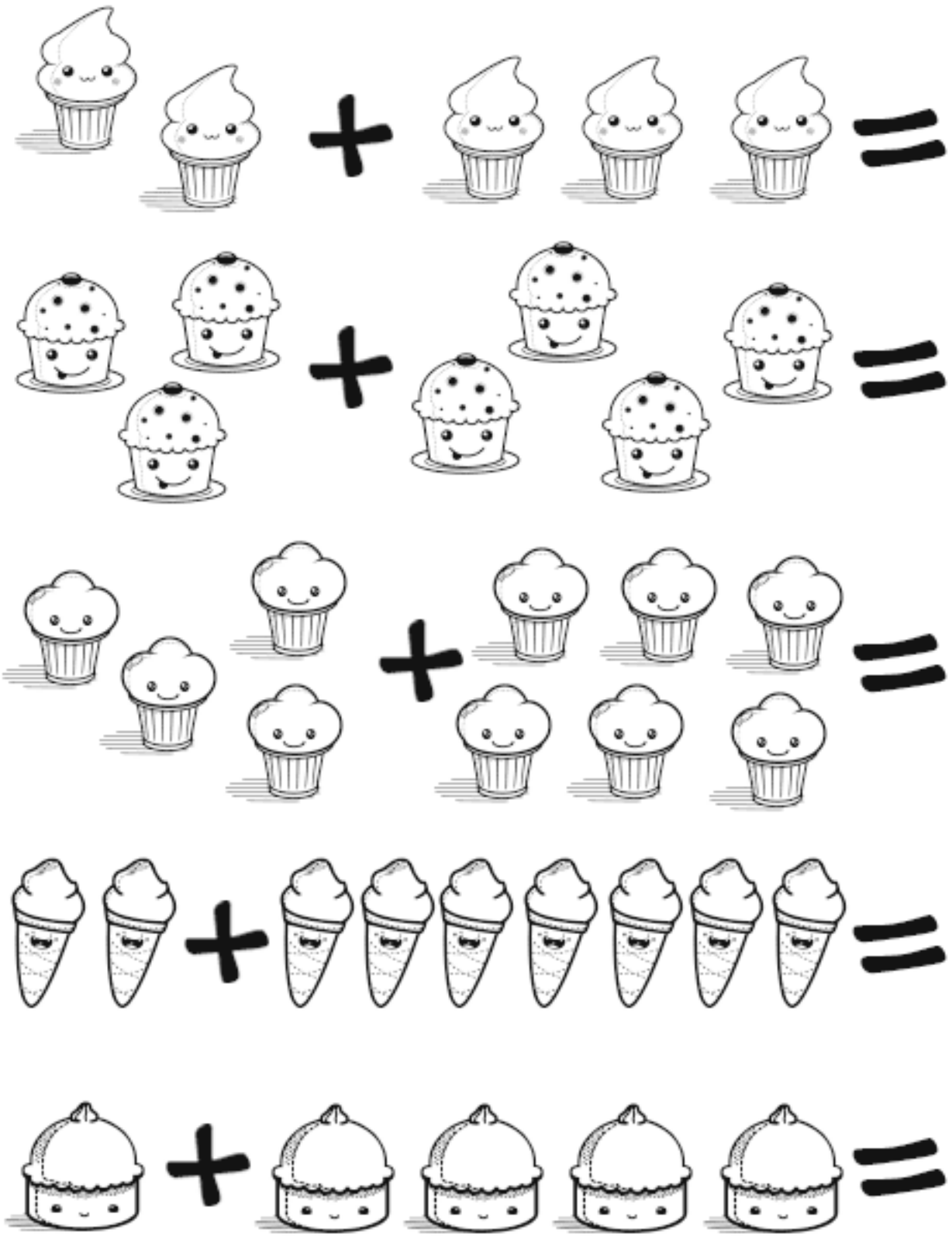

Escribe el resultado de estas sumas. Puedes colorear los dibujos de postres.

Nombre: _____

Aprender a sumar con dibujos (3)

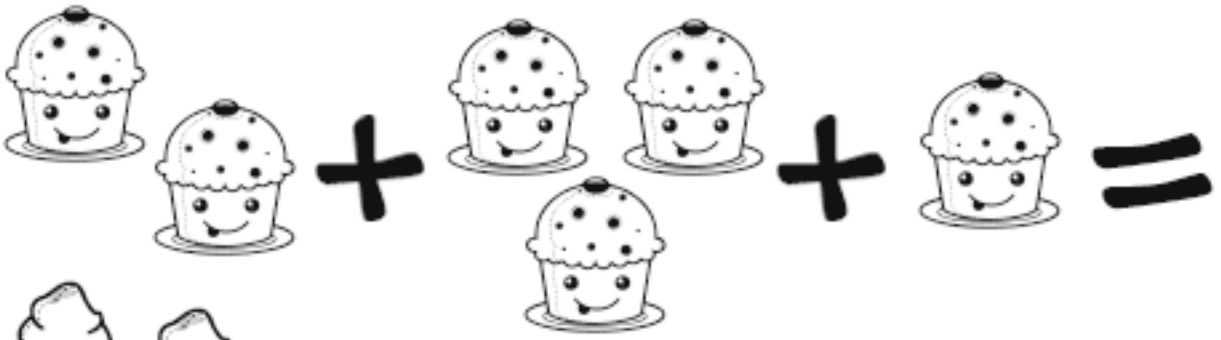

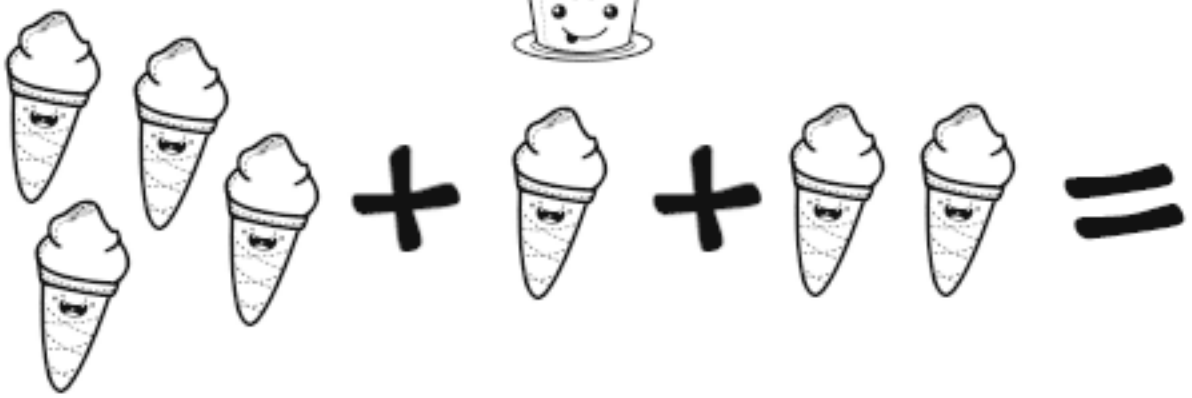

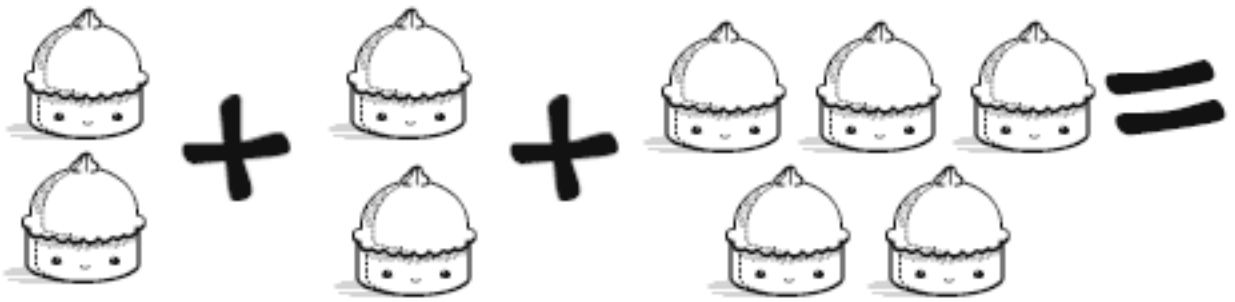

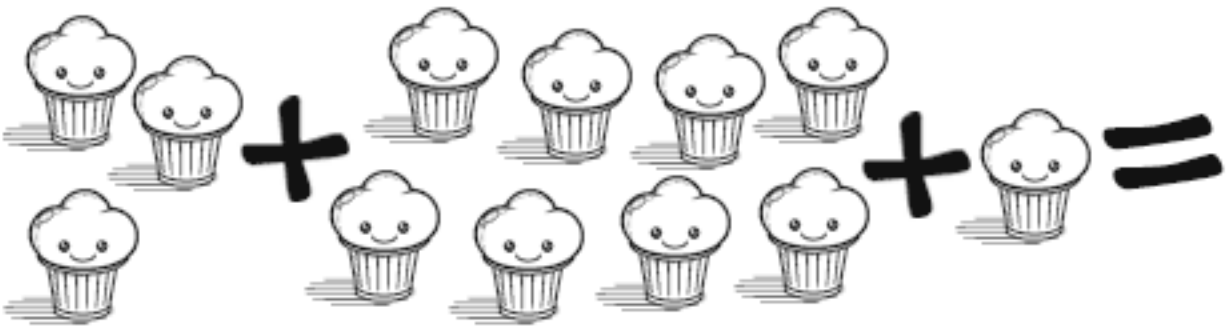

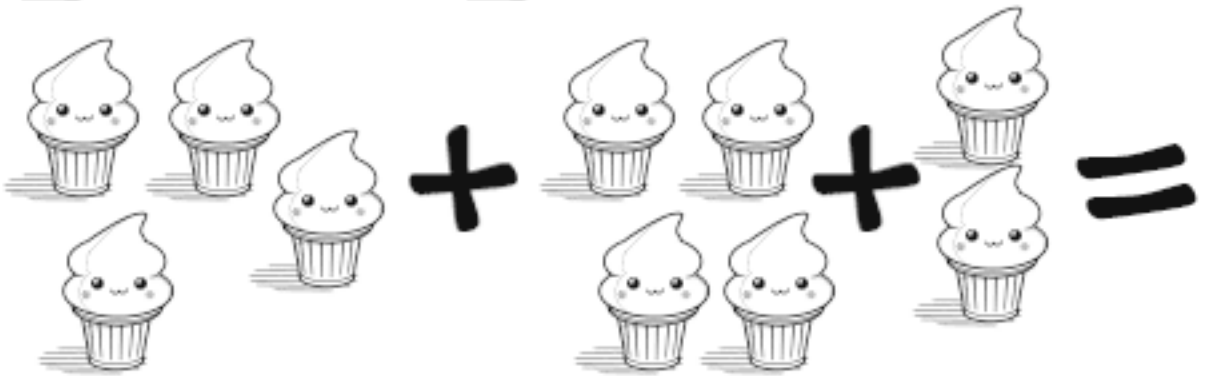

Escribe el resultado de estas sumas. Puedes colorear los dibujos de postres.

Completa las restas

Completa estas restas para que los resultados sean correctos.

3 - 2 = 1

5 - ___ = 2

___ - 5 = 3

___ - 1 = 6

7 - ___ = 4

___ - 5 = 3

___ - 1 = 2

Completa las sumas

Completa estas sumas para que los resultados sean correctos.

1 + 4 = 5

3 + ___ = 9

___ + 1 = 8

4 + ___ = 7

2 + ___ = 4

___ + 2 = 3

Nombre: _____

¿Cuantos hay?

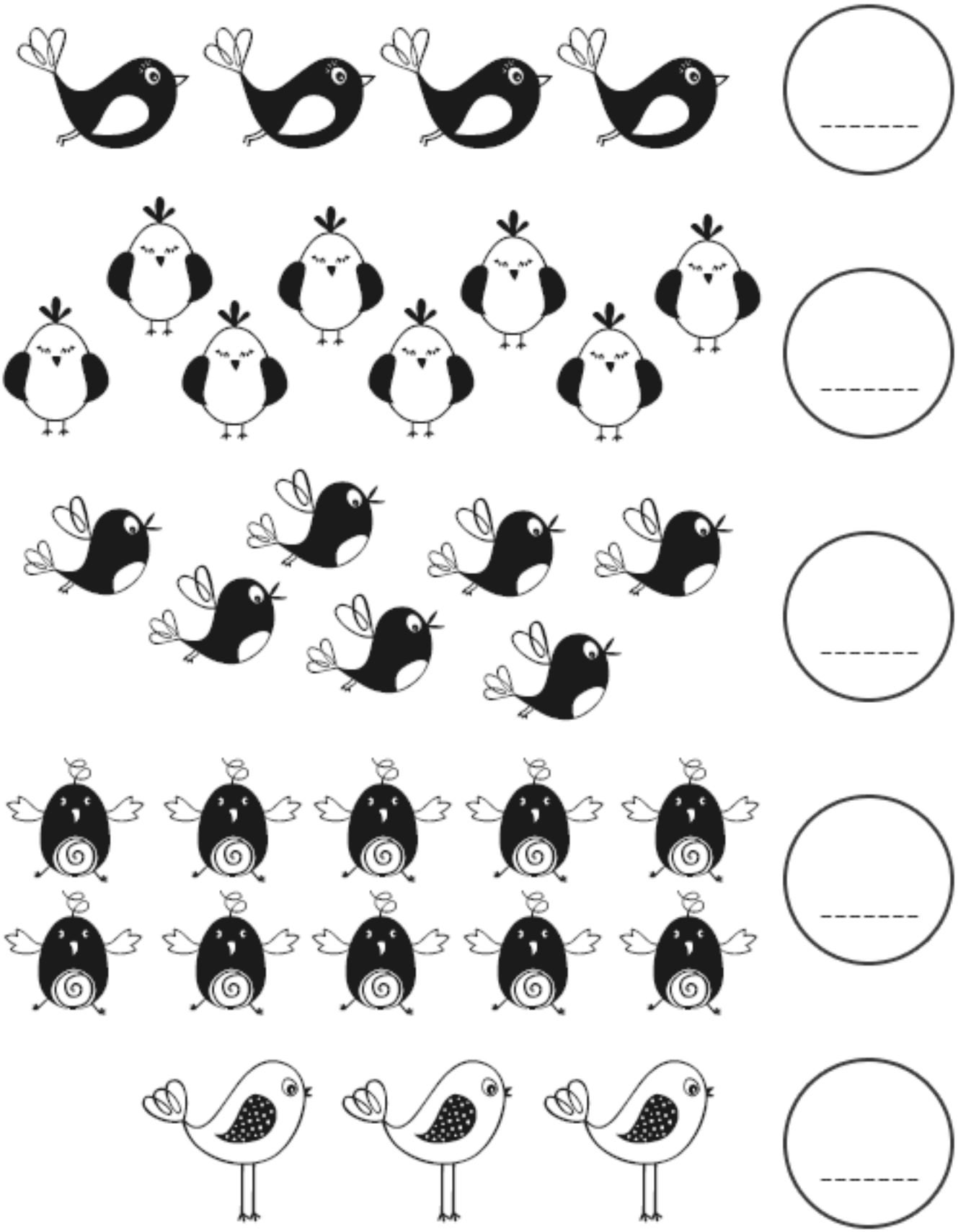

Nombre: _____

¿Cuantos hay?

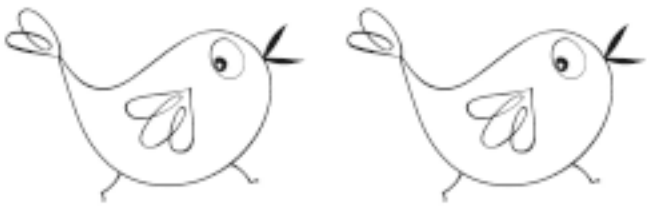

_____

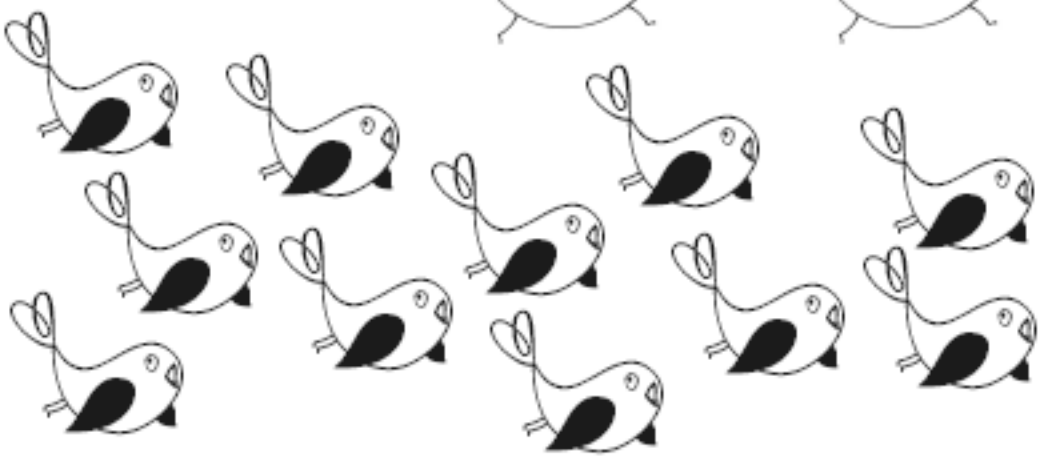

_____

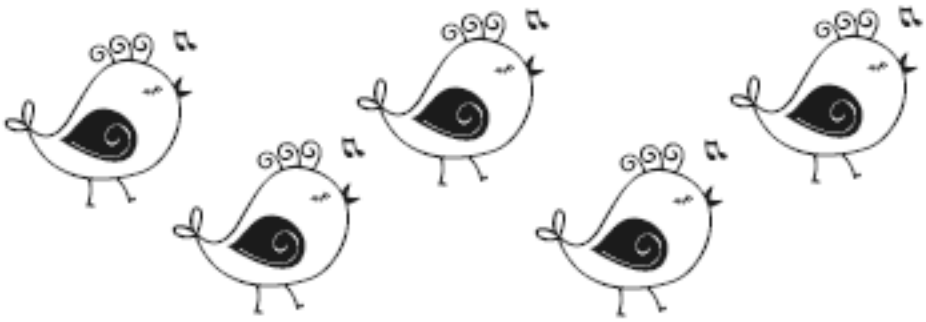

_____

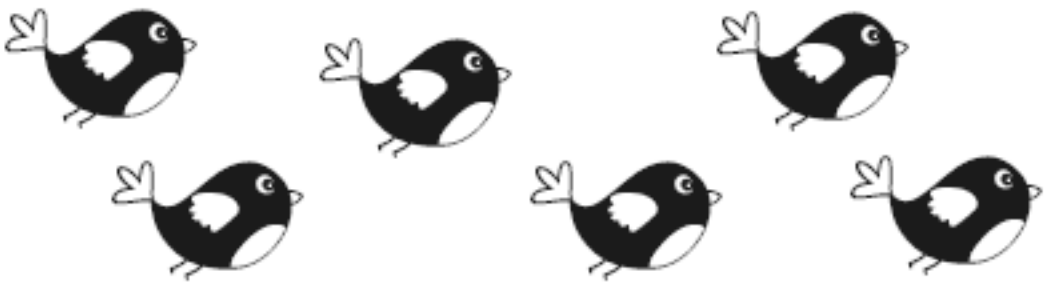

_____

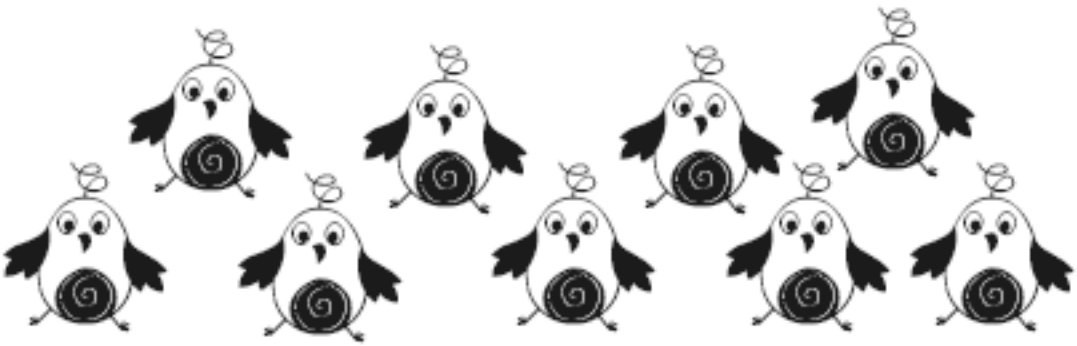

_____

Nombre: _____

¿Cuantos hay?

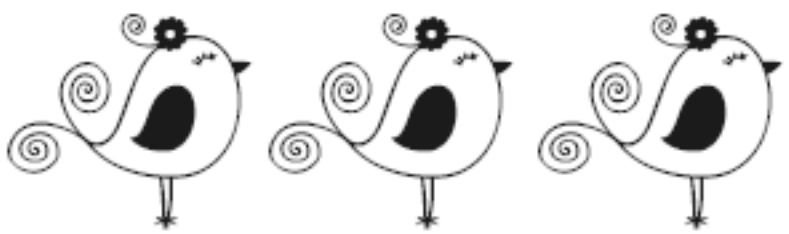

_____

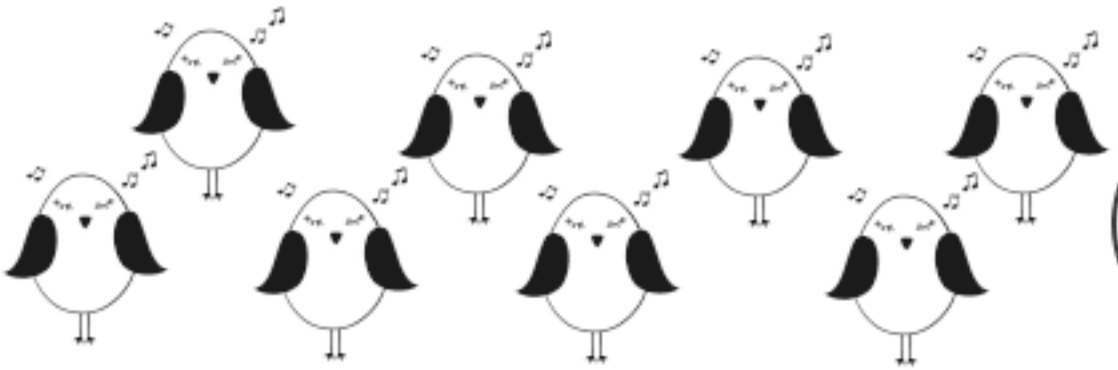

_____

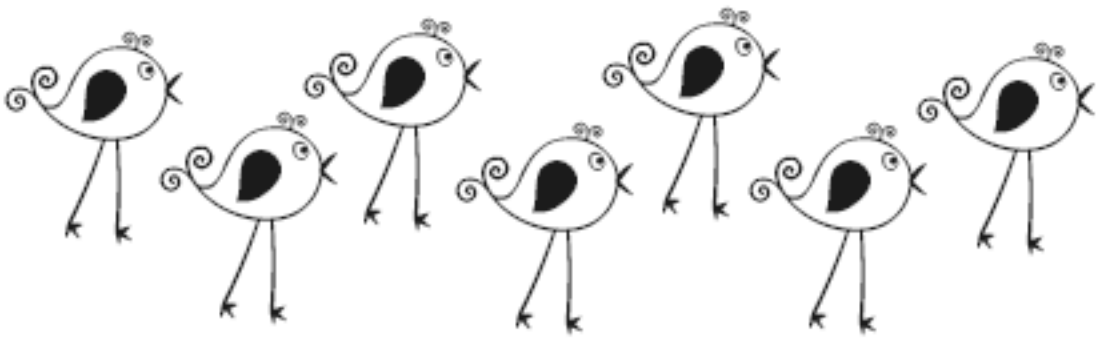

_____

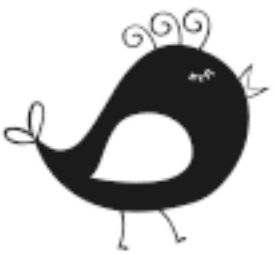

_____

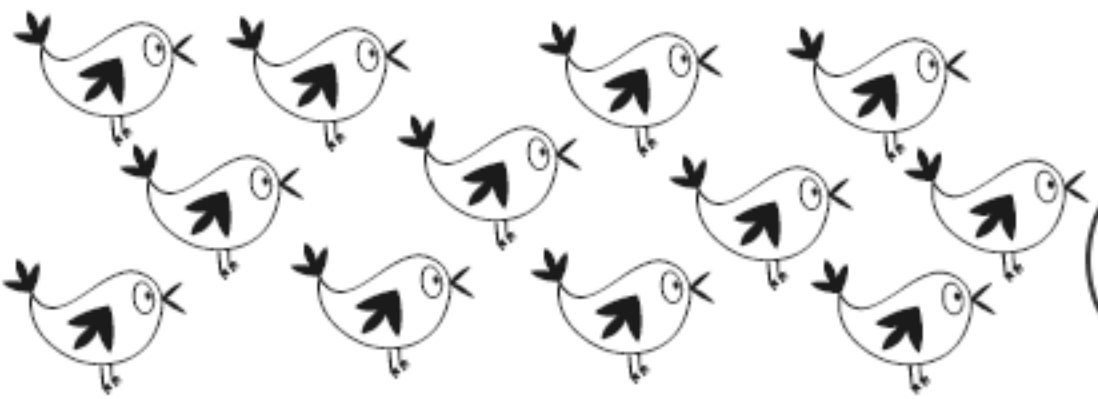

_____

Nombre: _____

Aprender a sumar (4)

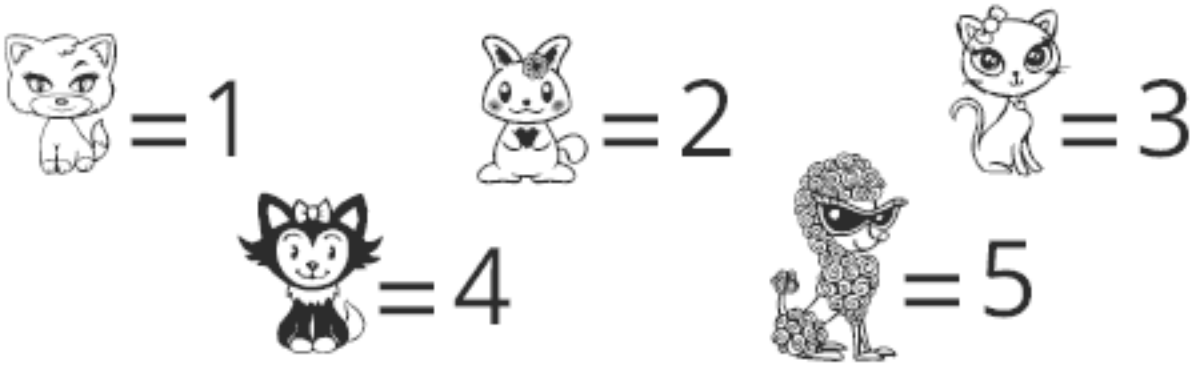

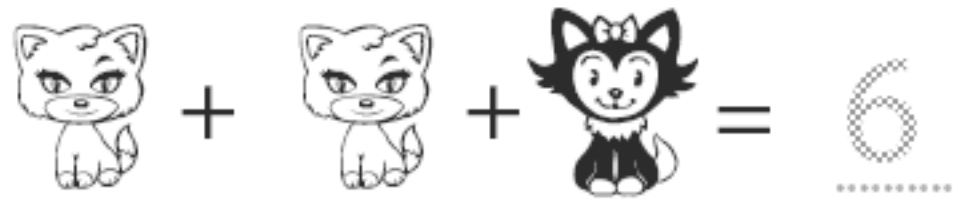

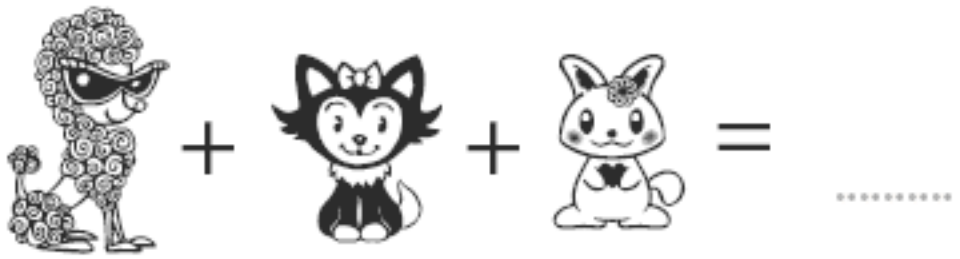

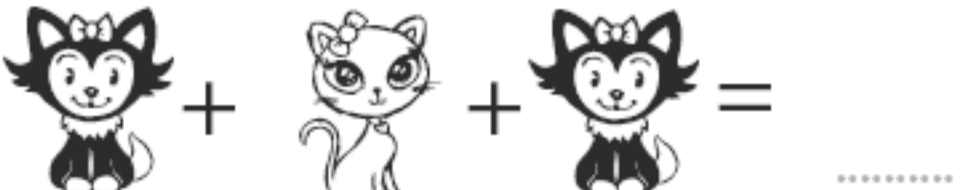

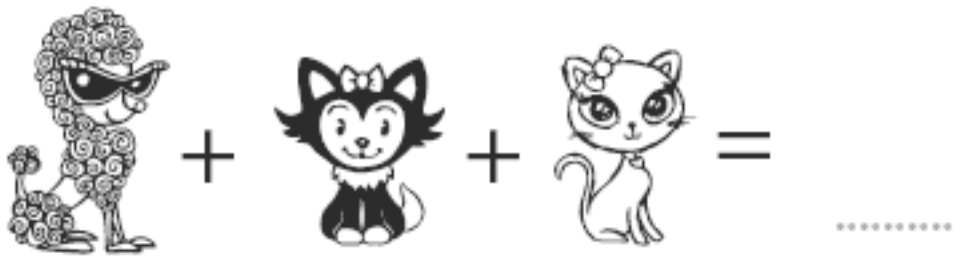

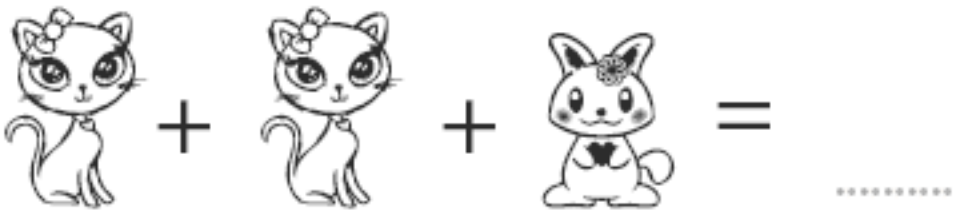

Rellena estas sumas según estas reglas:

Nombre: _____

Contando objetos

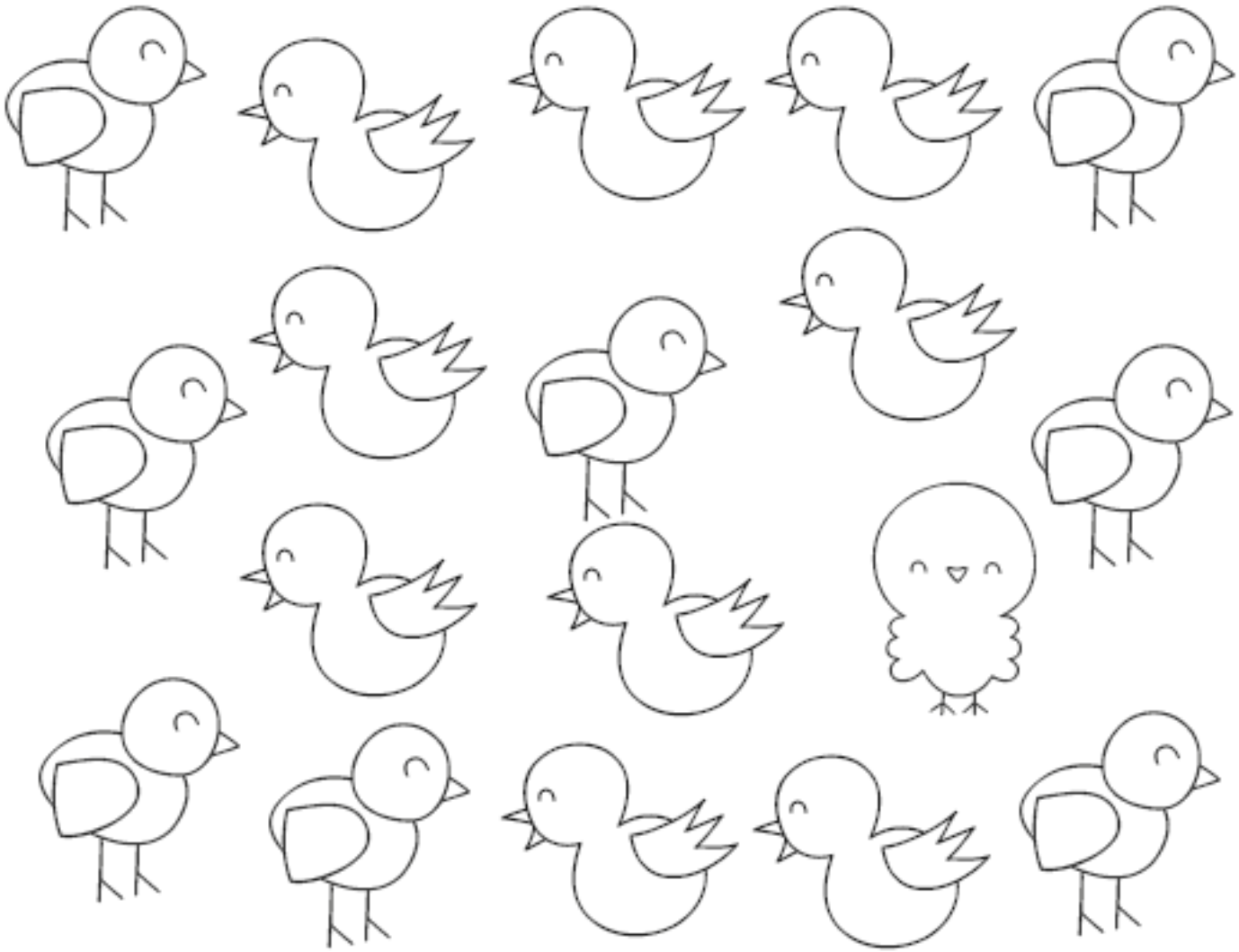

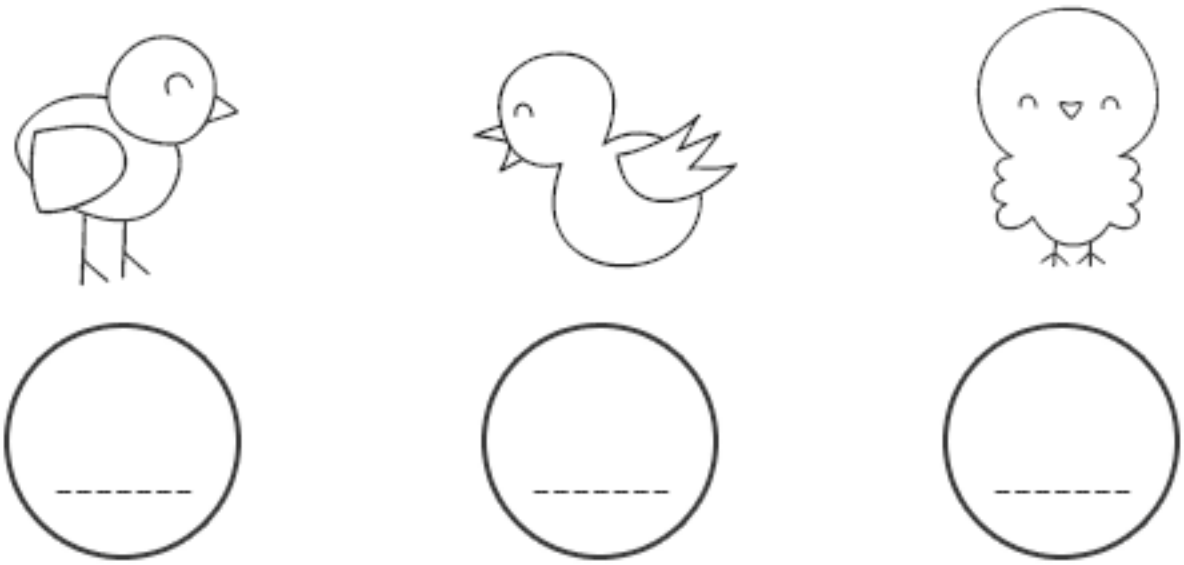

Nombre: _____

Aprender a restar con dibujos (2)

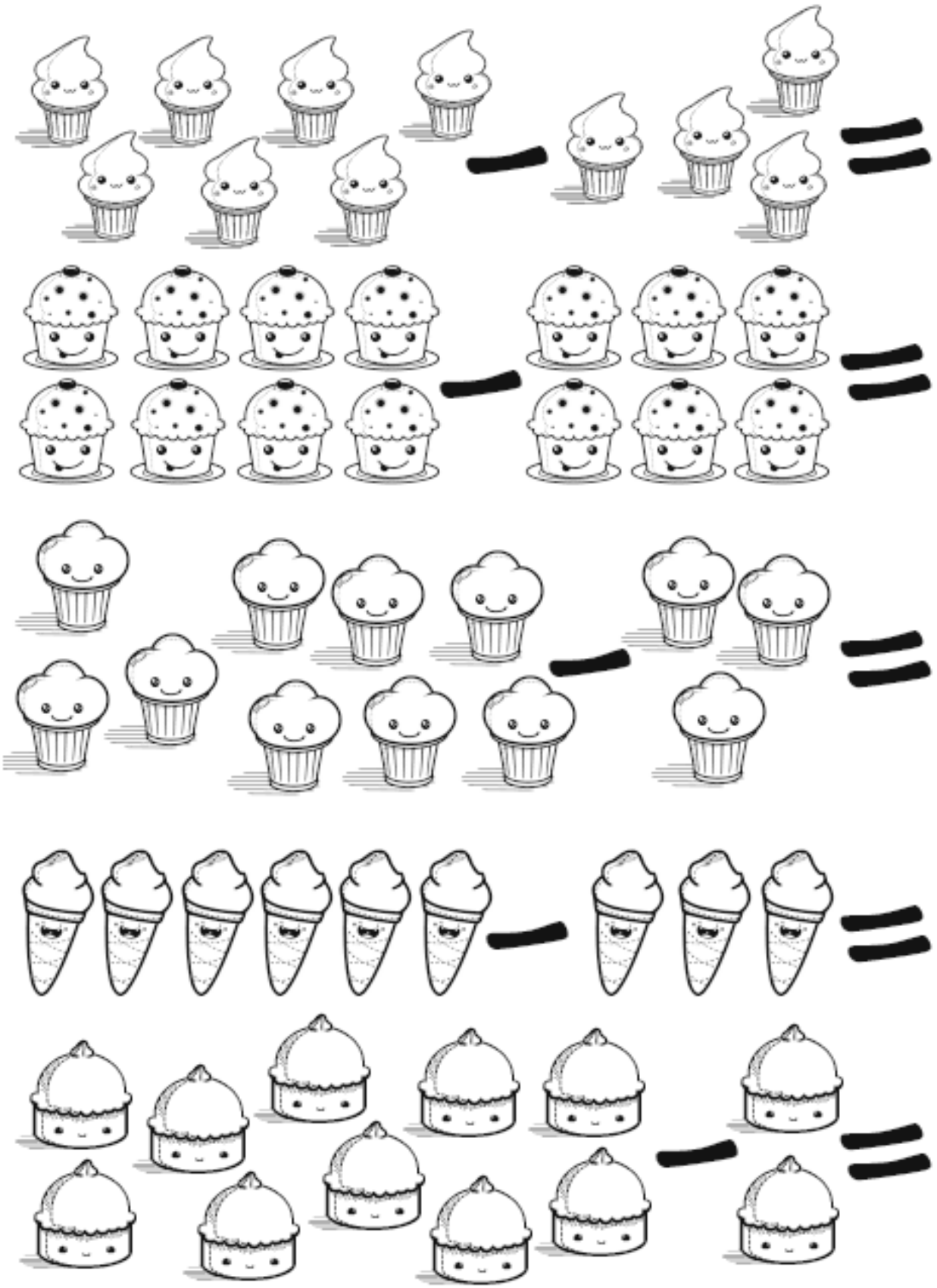

Escribe el resultado de estas restas. Puedes colorear los dibujos de postres.

Nombre: _____

¿Cuántos hay?

Escribe el número de flores en cada maceta. Colorea los dibujos.

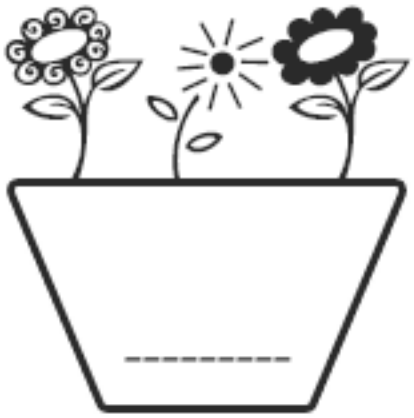

_____

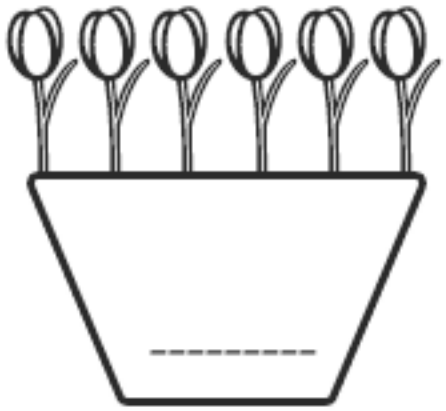

_____

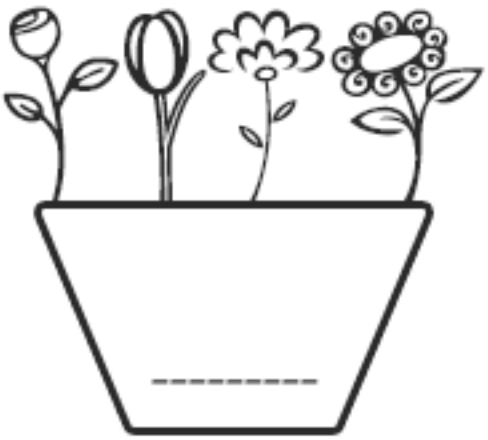

_____

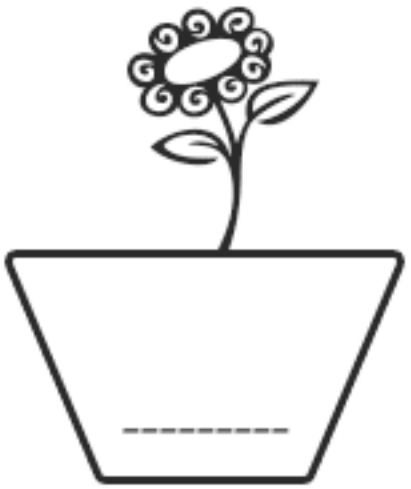

_____

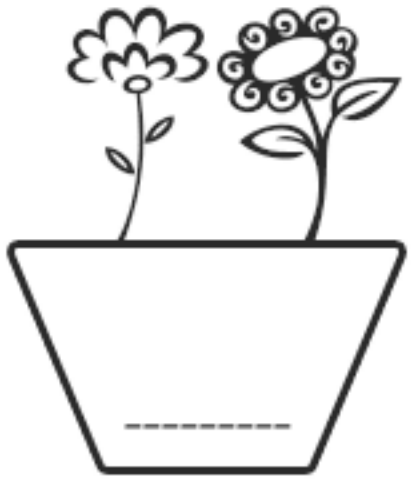

_____

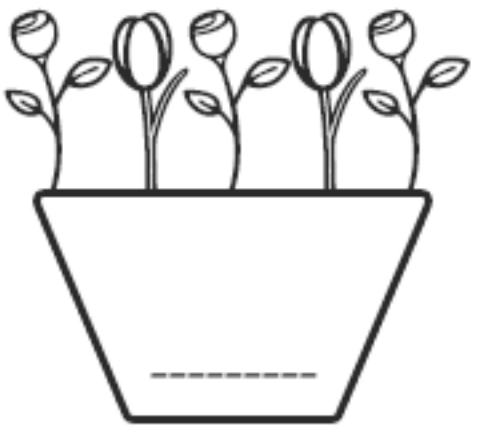

_____

Nombre: _____

Aprender a sumar (2)

Resuelve y rellena estas sumas según estas reglas:

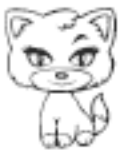 = 1

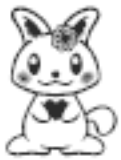 = 2

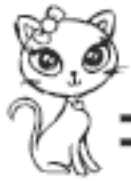 = 3

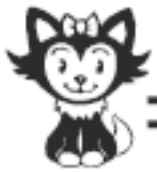 = 4

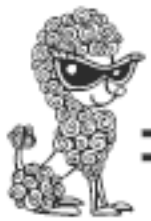 = 5

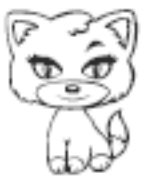 + 3 = 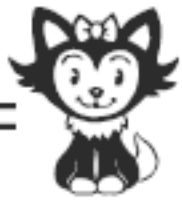

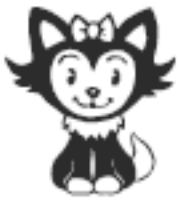 + 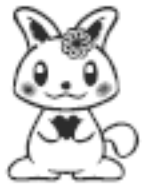 = ...

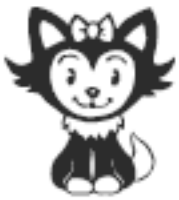 + 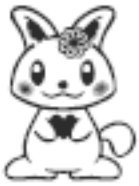 = ...

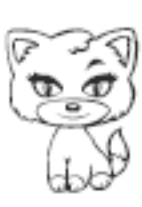 + 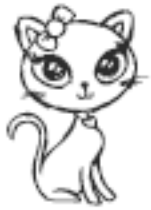 = ...

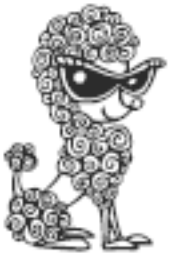 + 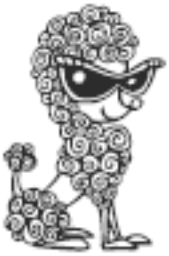 = ...

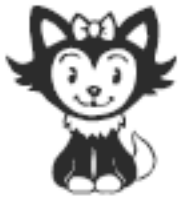 + ... = 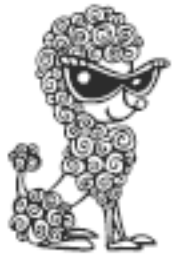

..... + 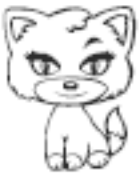 = 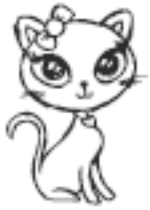

..... + 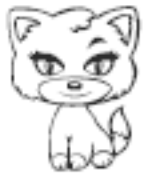 = 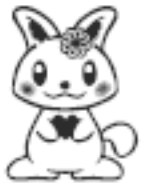

Nombre: _____

Sumas con animales (4)

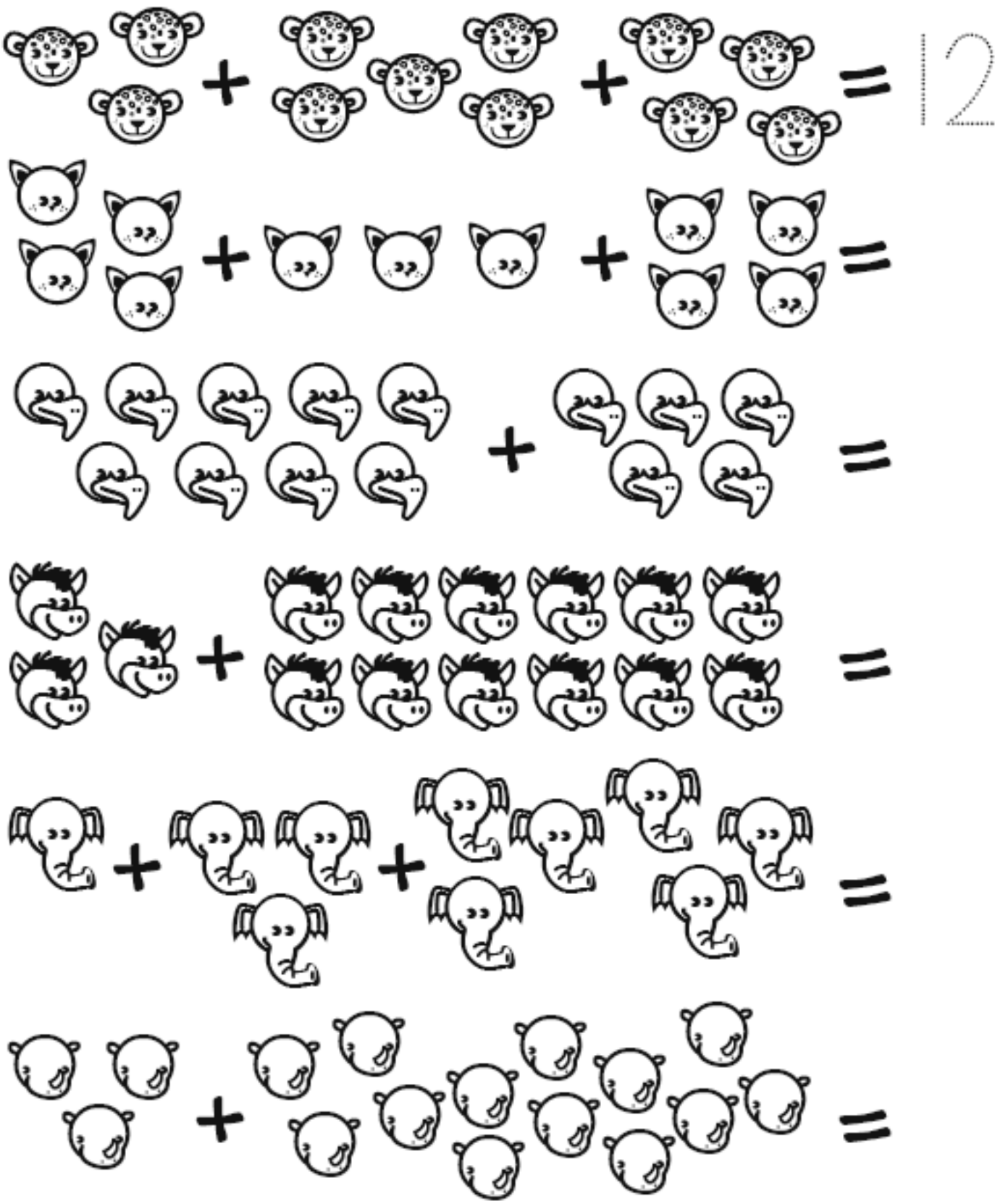

Escribe el resultado de estas sumas y colorea los animales.

Nombre: _____

La tabla del 2

Resuelve estas multiplicaciones con la tabla del 2.

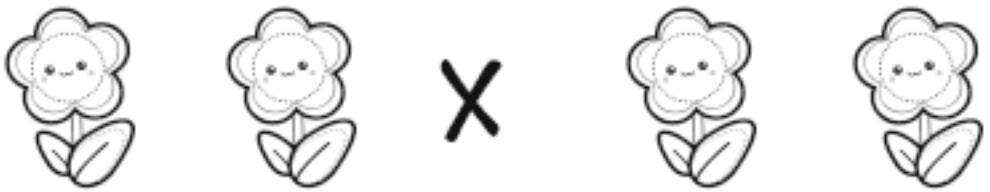

= _____

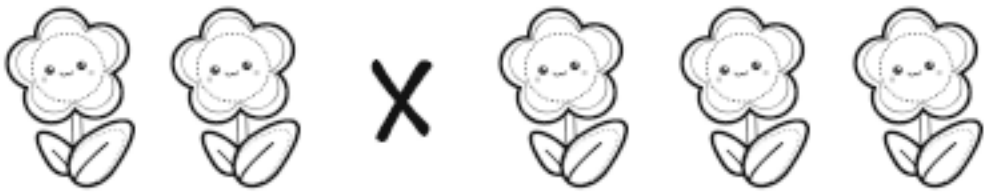

= _____

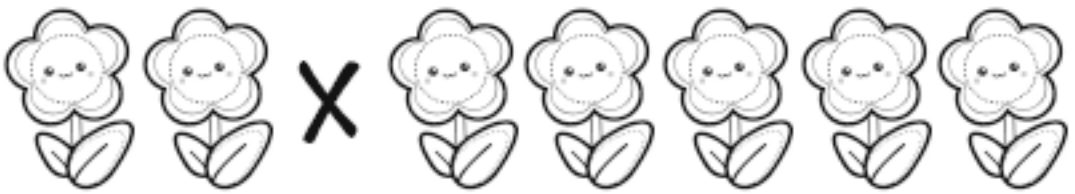

= _____

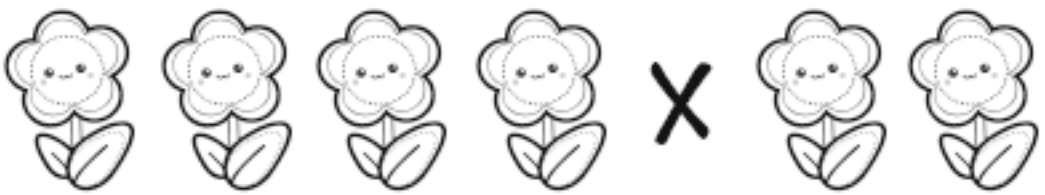

= _____

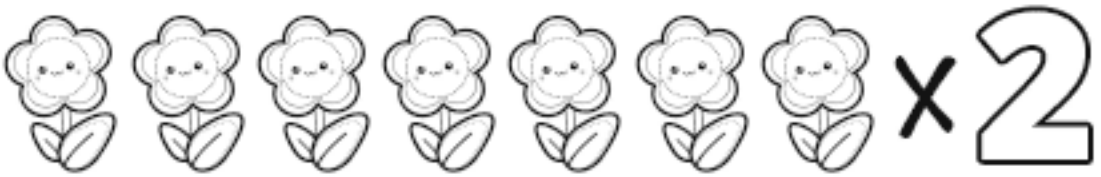

= _____

2 x 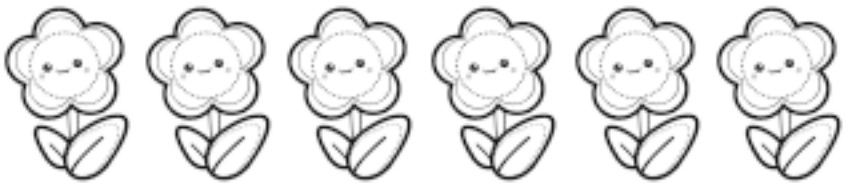

= _____

Completa las sumas (2)

Completa estas sumas para que los resultados sean correctos.

2 + 1 + 2 = 5

3 + 3 + ___ = 10

7 + ___ + 5 = 14

___ + 4 + 1 = 7

2 + 7 + ___ = 12

3 + ___ + 9 = 16

___ + 3 + 1 = 11

Nombre: _____

Aprender a restar con dibujos

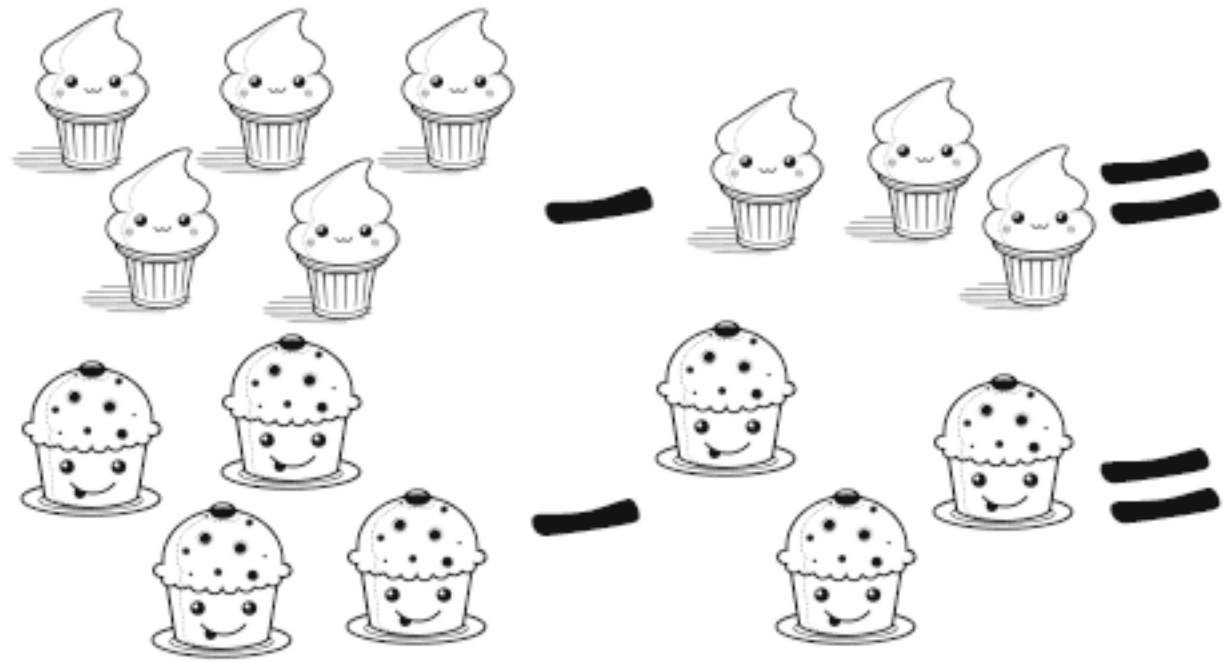

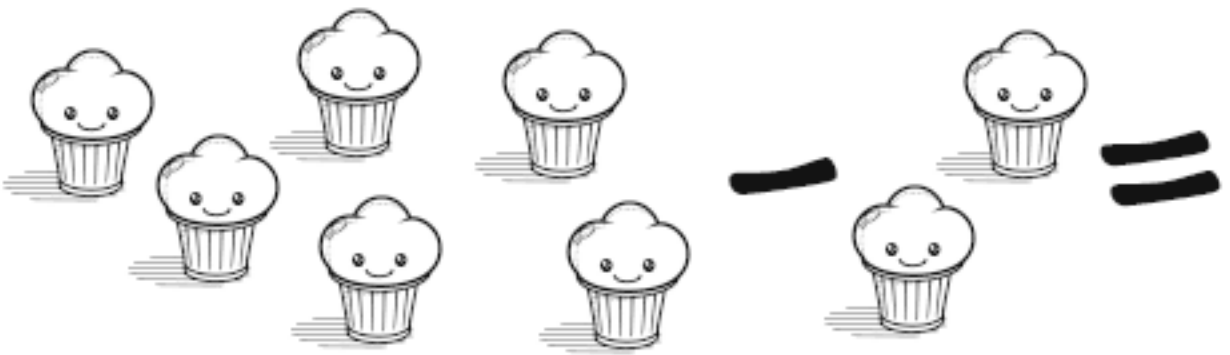

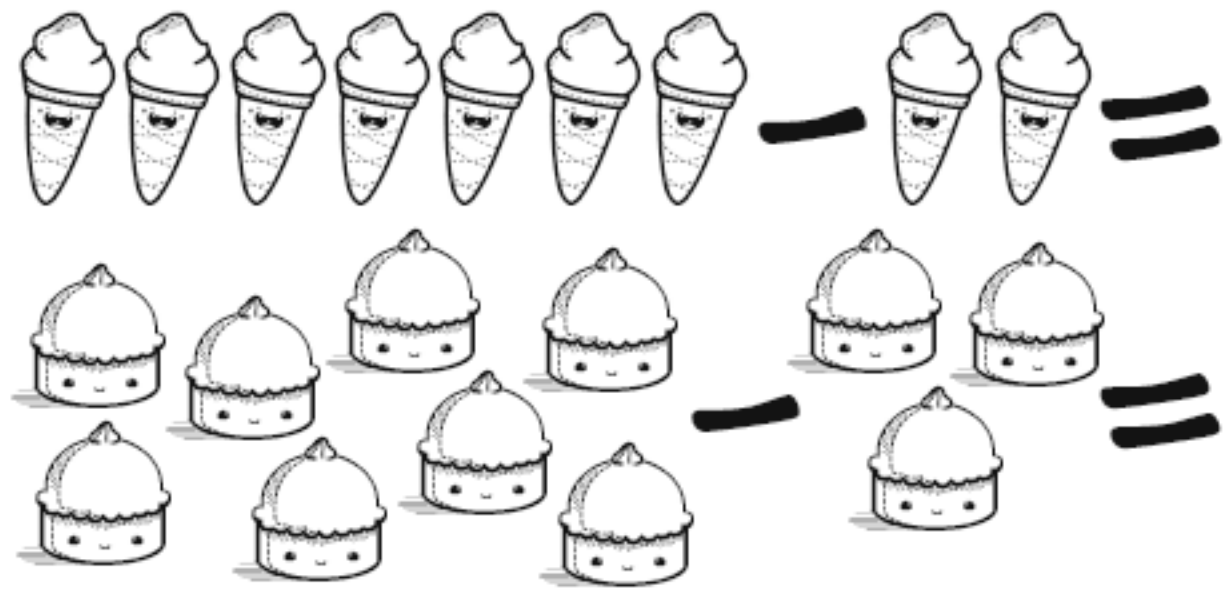

Escribe el resultado de estas restas. Puedes colorear los dibujos de postres.

Nombre: _____

Restas gráficas

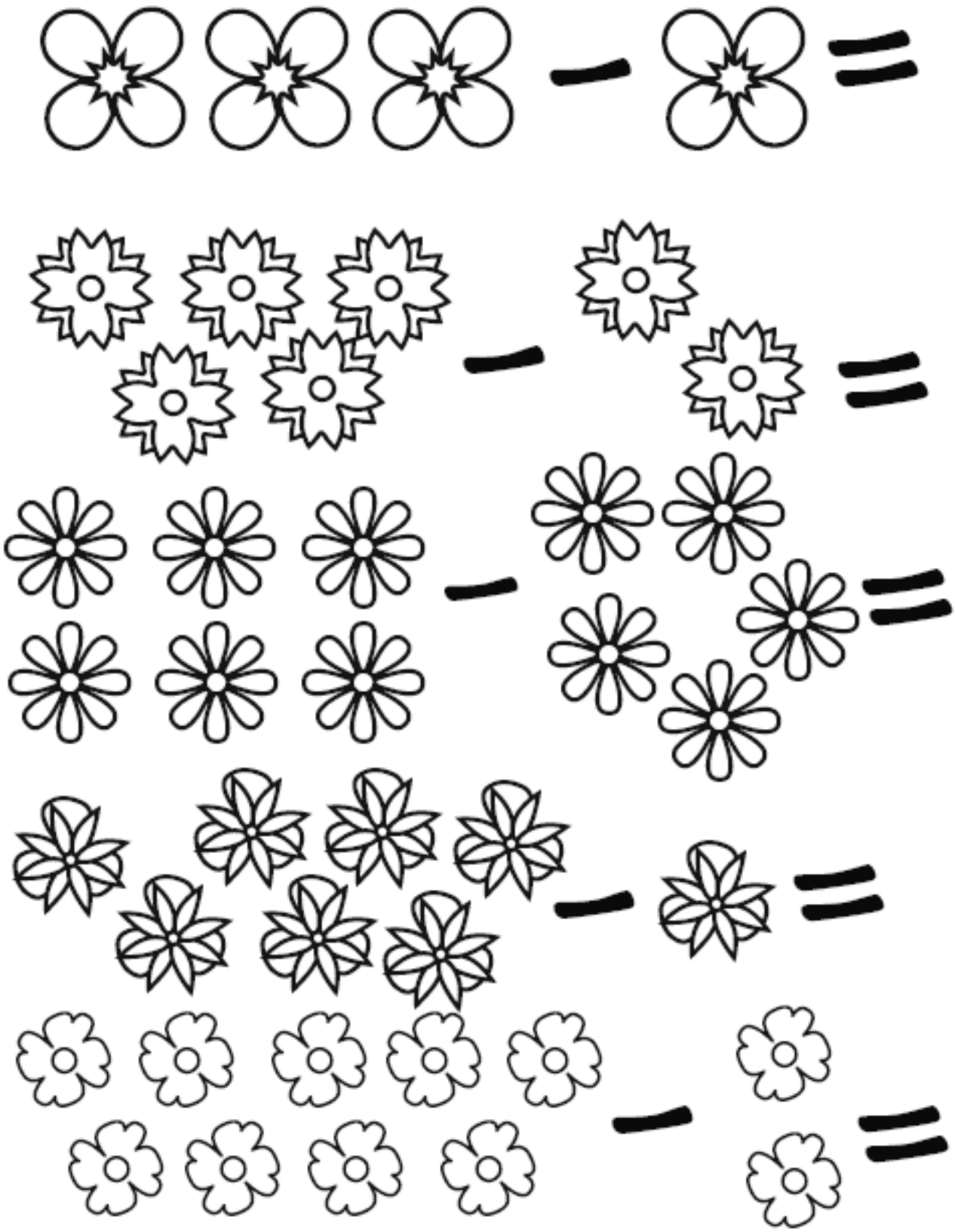

Escribe el resultado de estas restas.

Agrupa a los animales

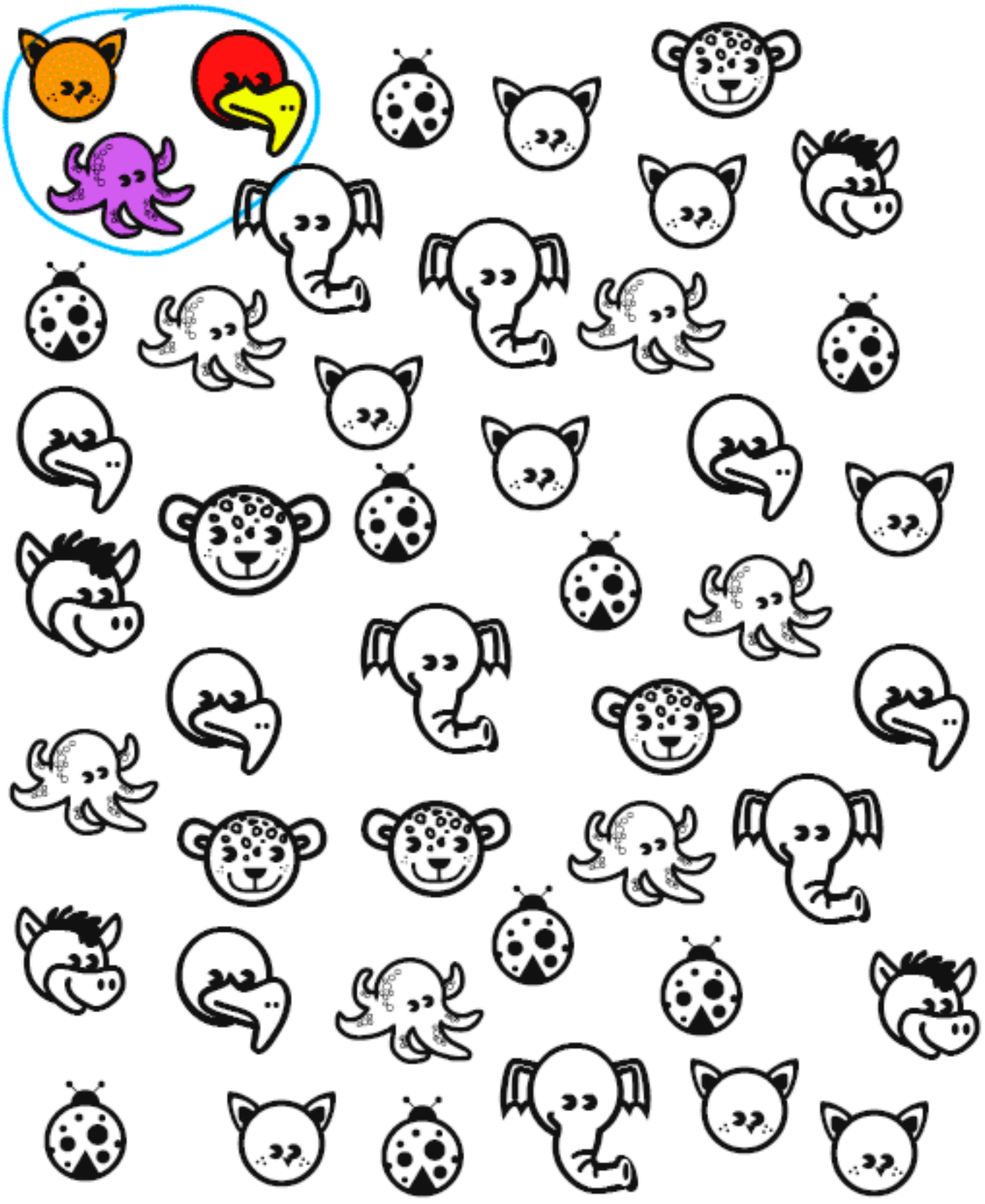

Rodea los animales en grupos de 3. También puedes pintar los dibujos.

Nombre:_____

Agrupa a los animales III

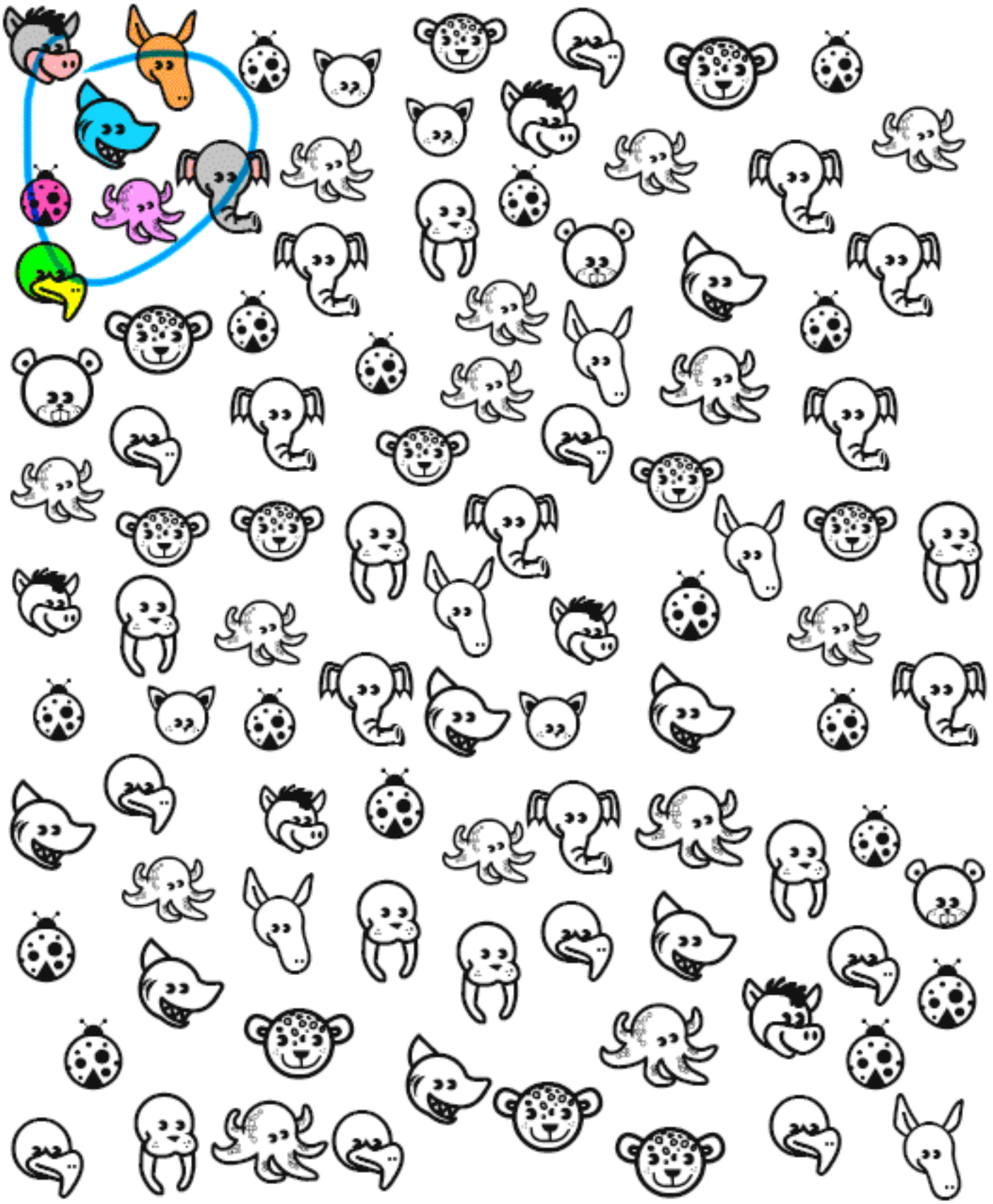

Rodea los animales en grupos de 7. También puedes pintar los dibujos.

Nombre: _____

Series numéricas

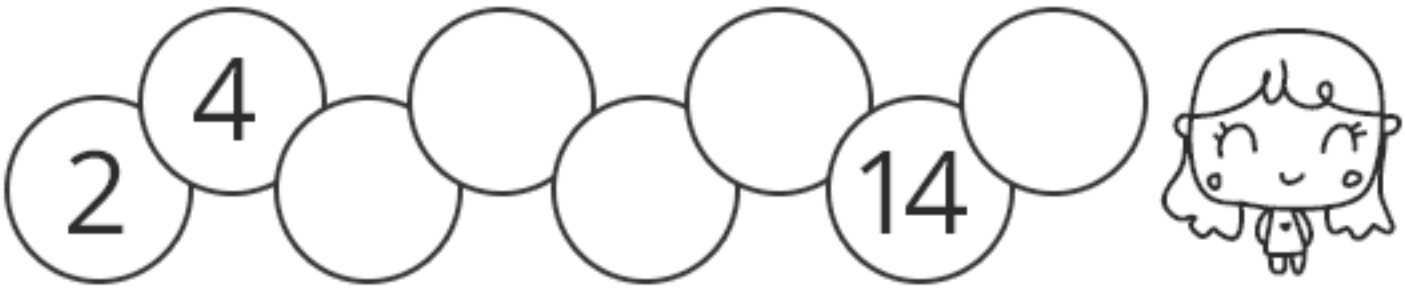

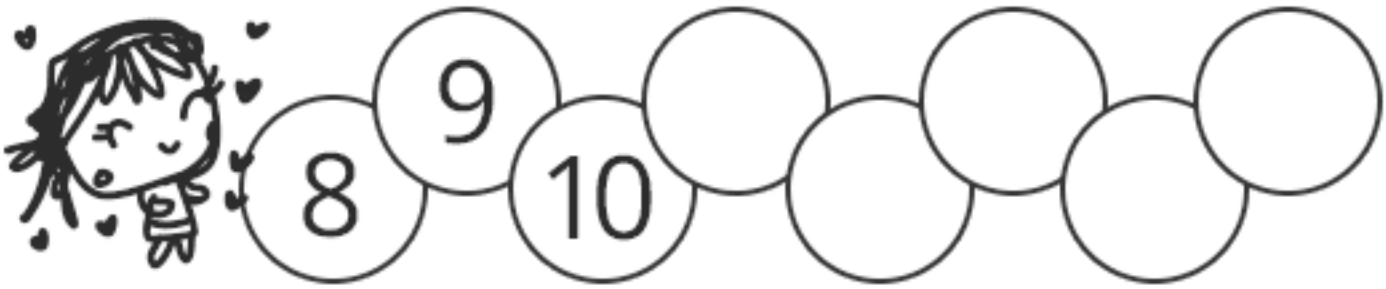

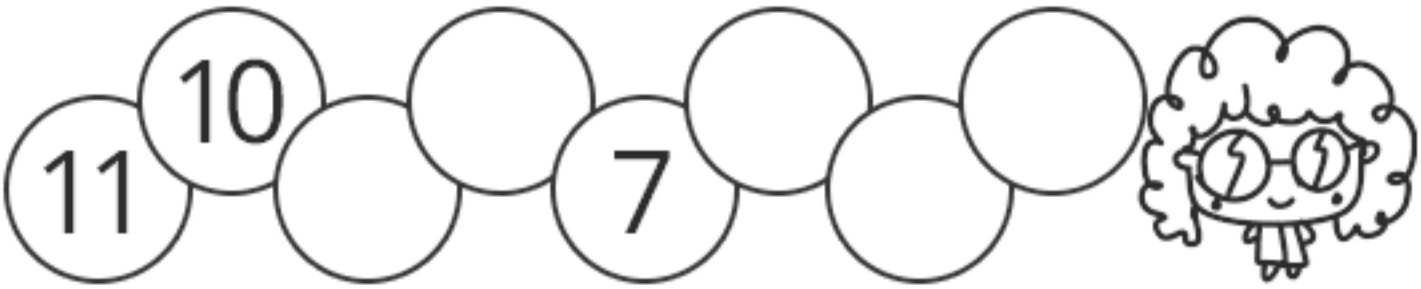

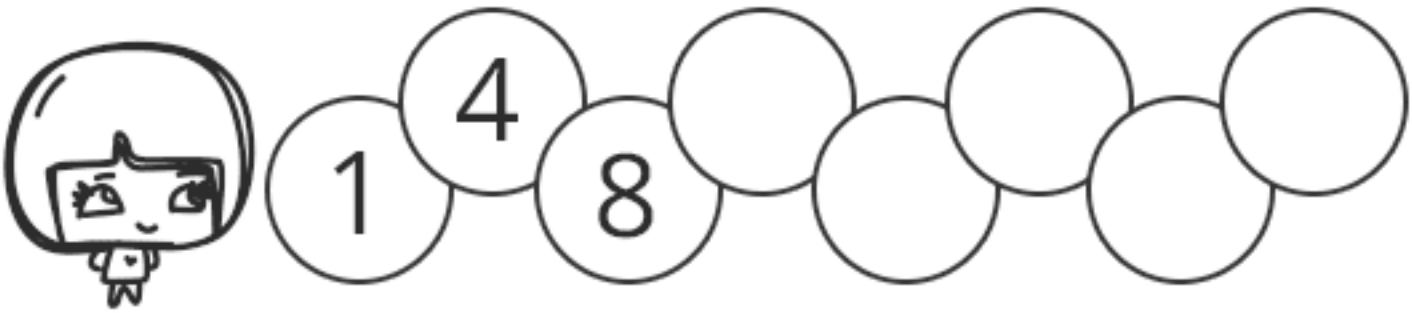

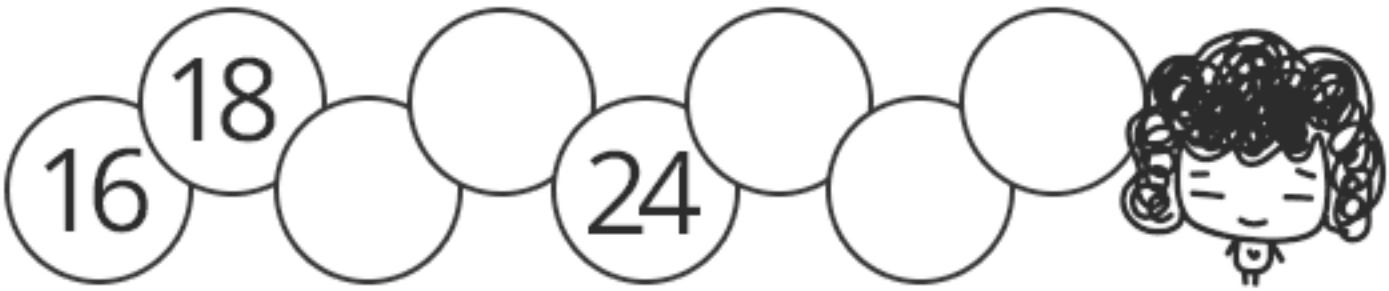

Nombre: _____

Series numéricas

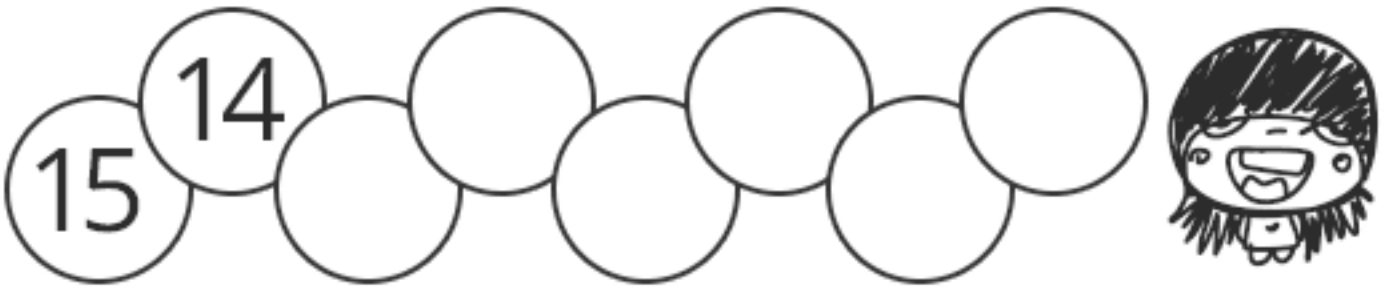

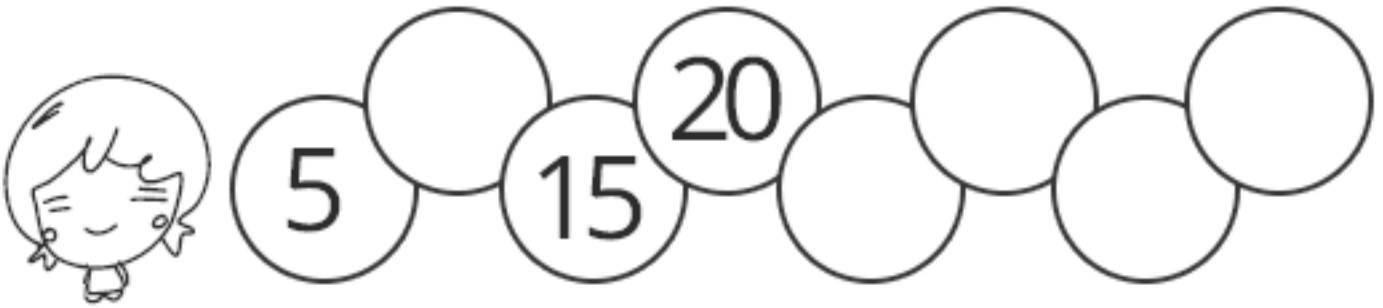

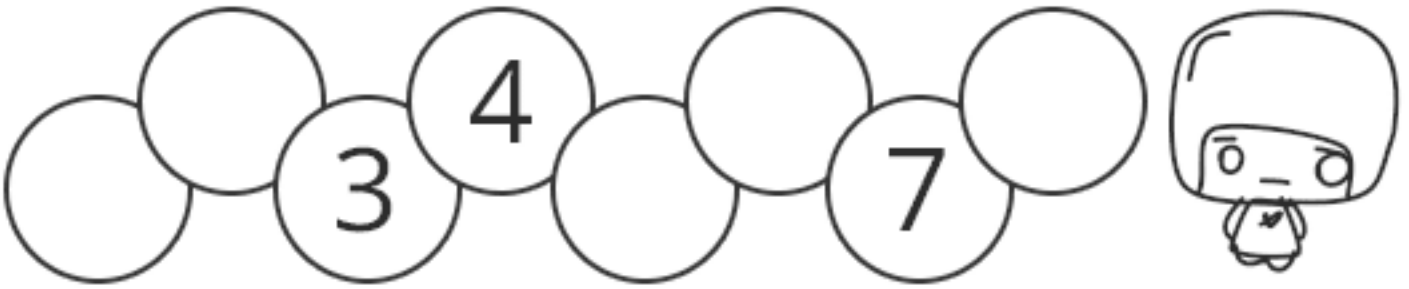

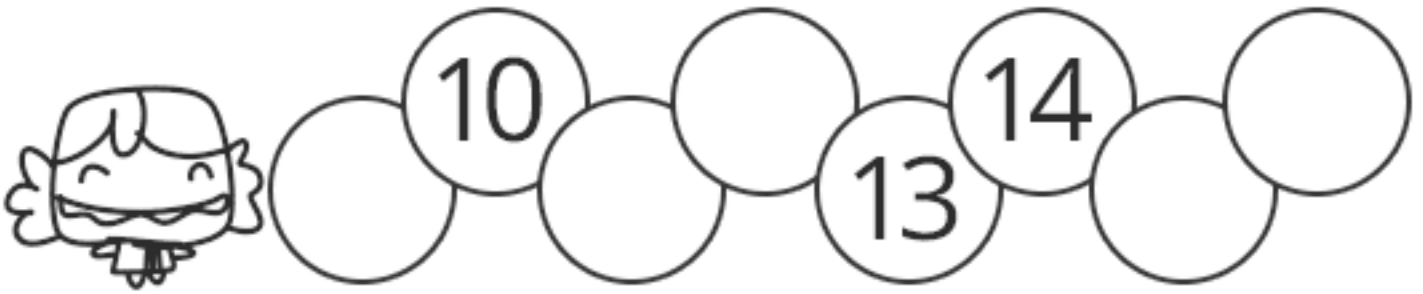

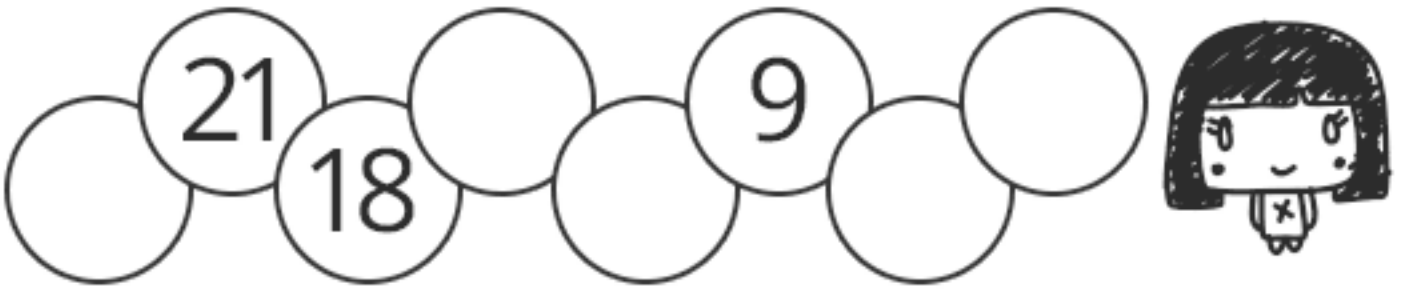

Nombre: _____

Series numéricas

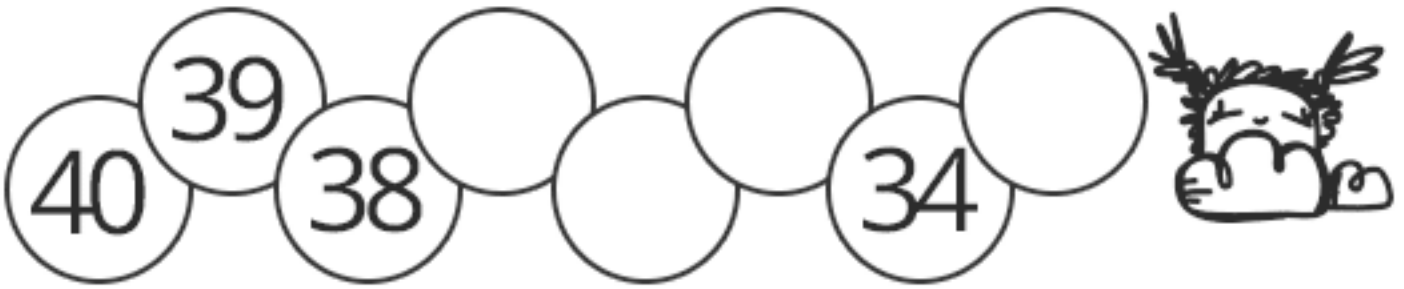

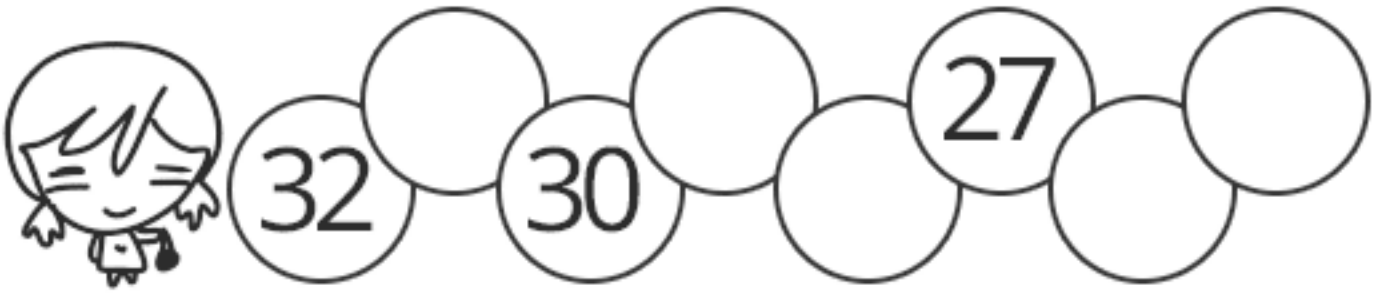

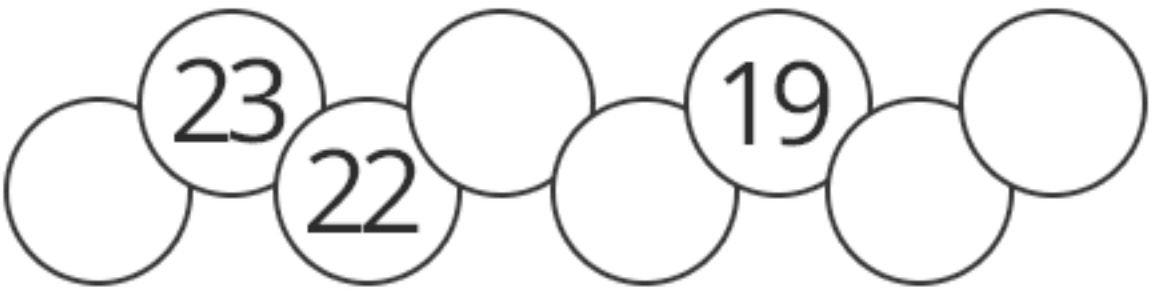

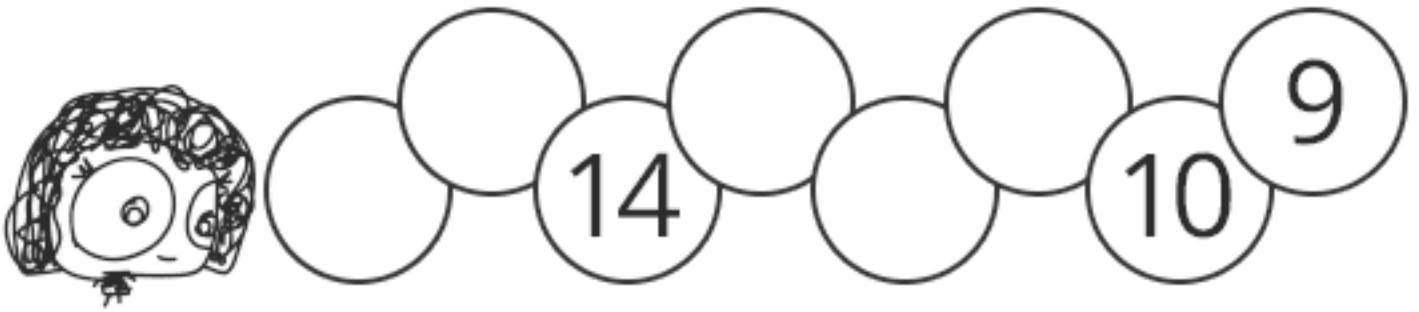

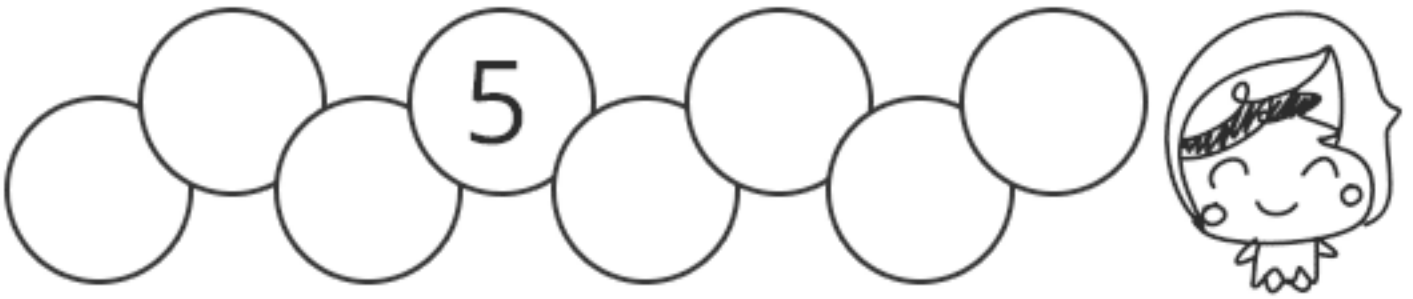

Nombre: _____

Sumas gráficas

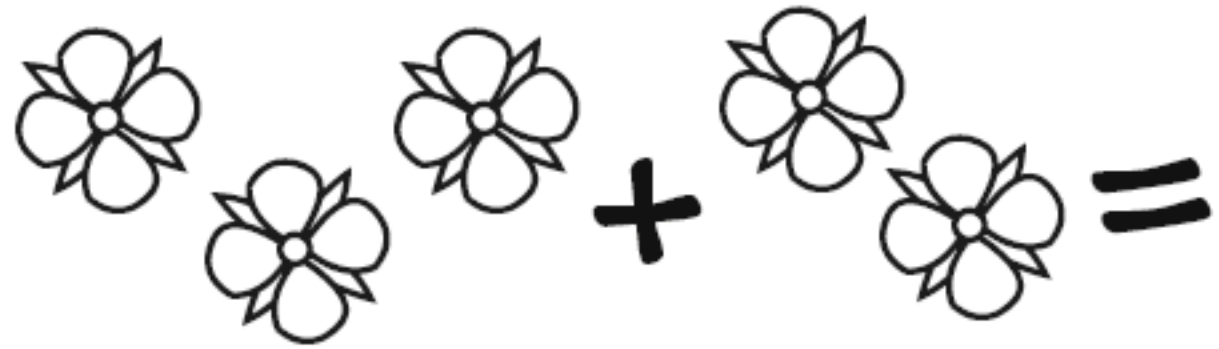

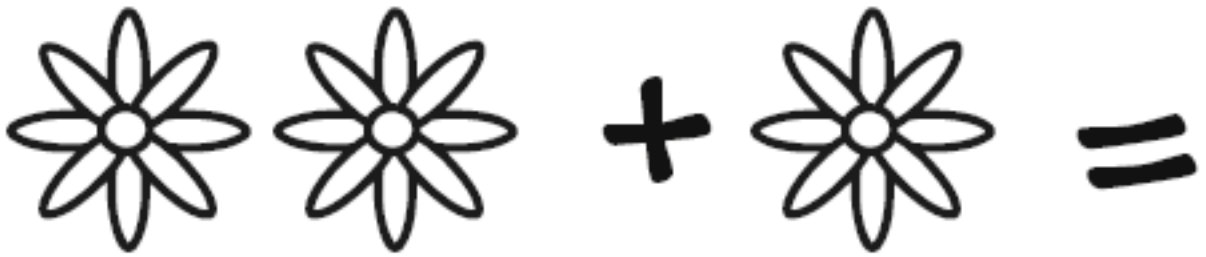

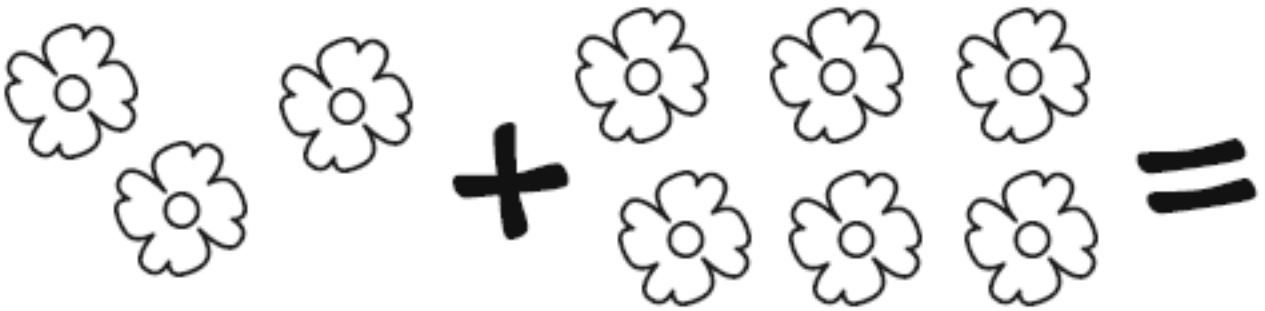

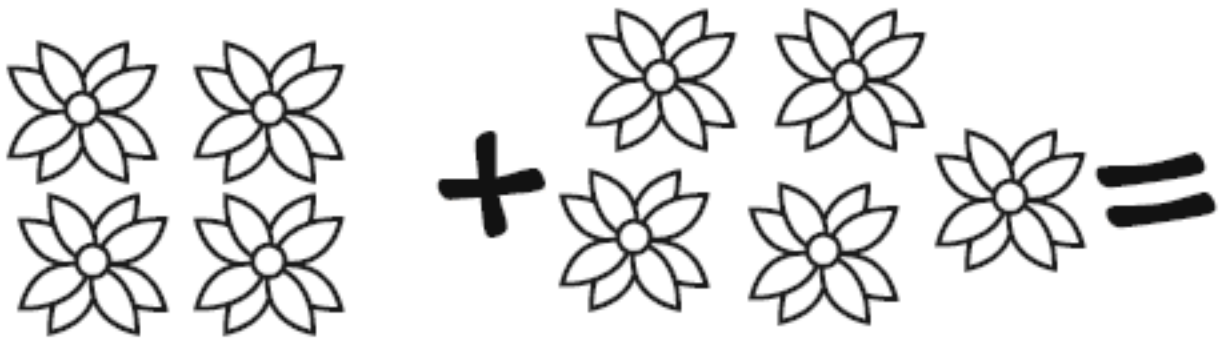

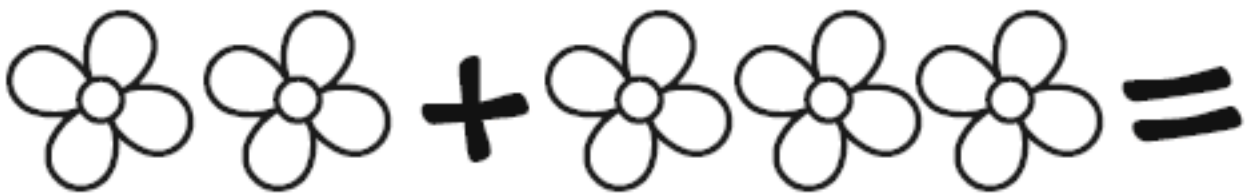

Nombre: _____

Sumas gráficas

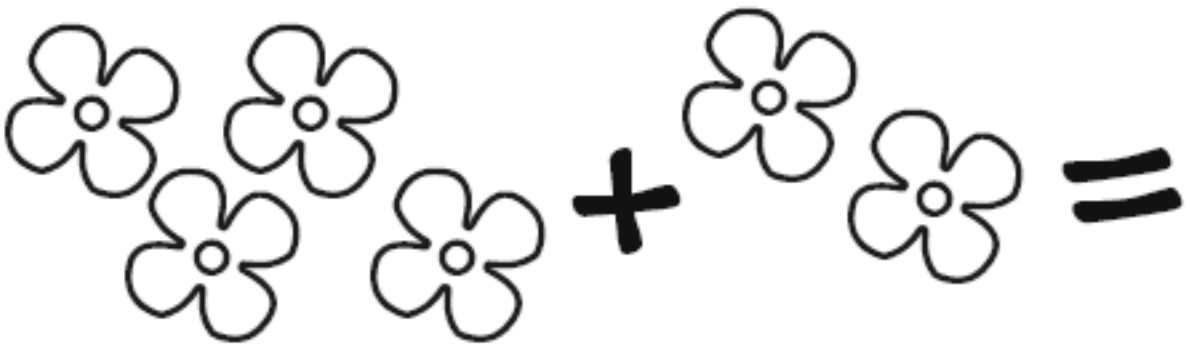

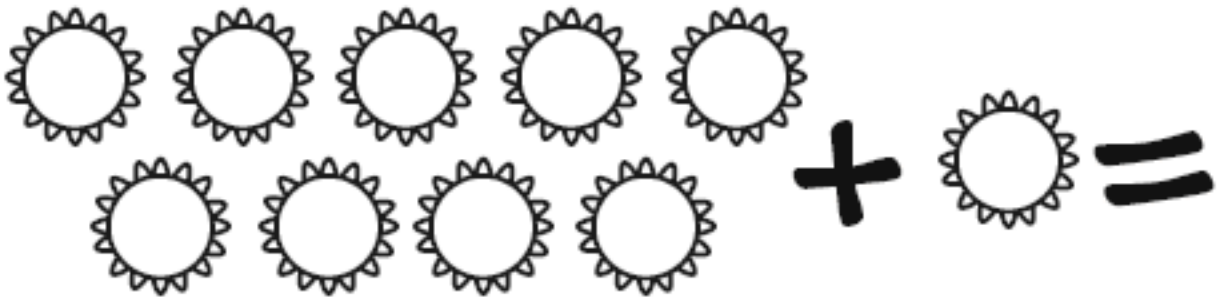

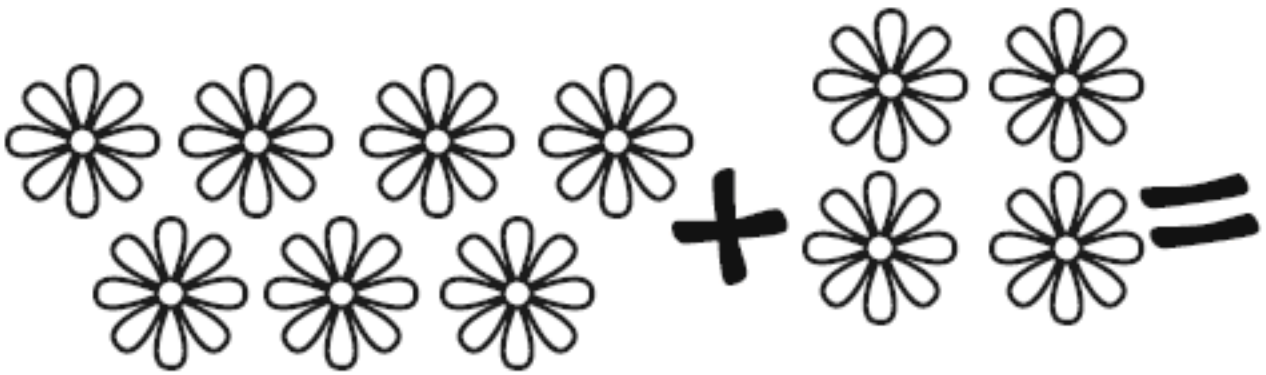

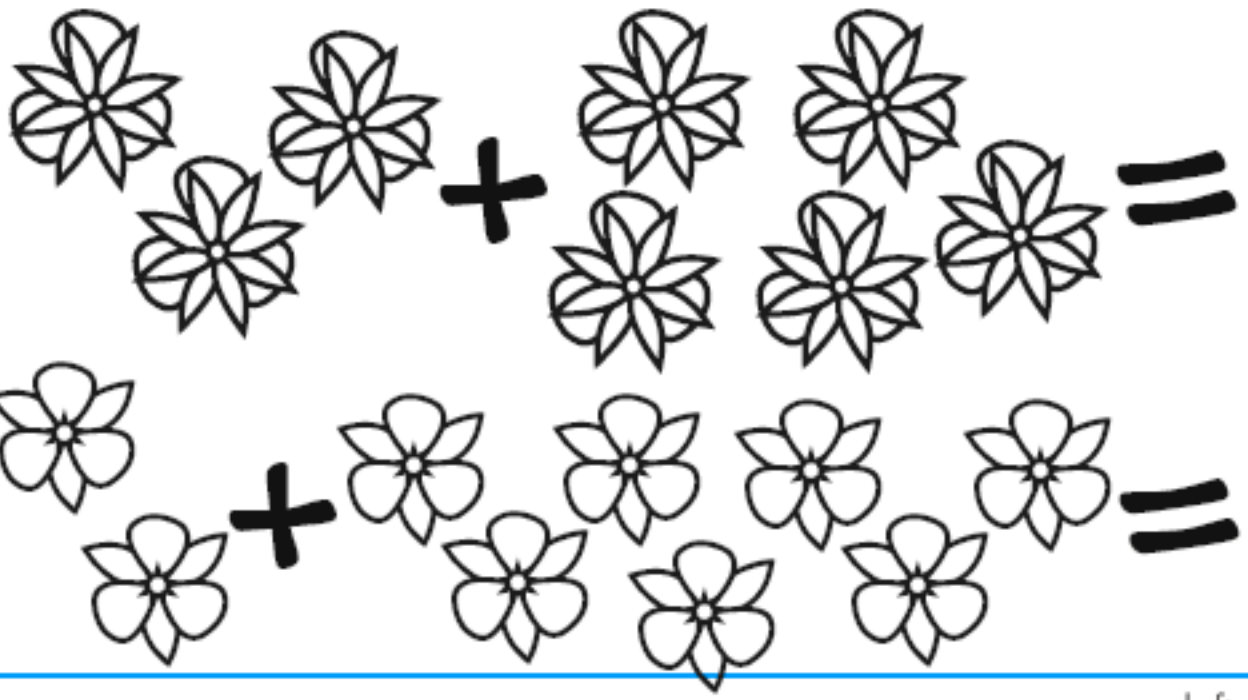

Nombre: _____

Sumas gráficas

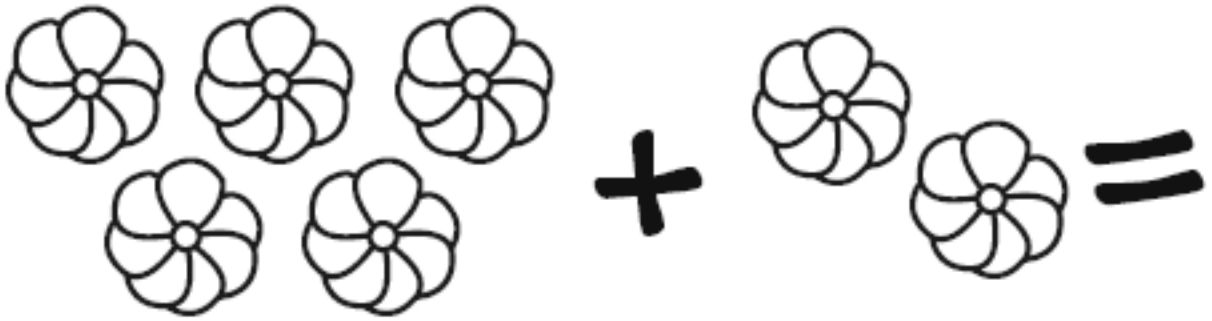

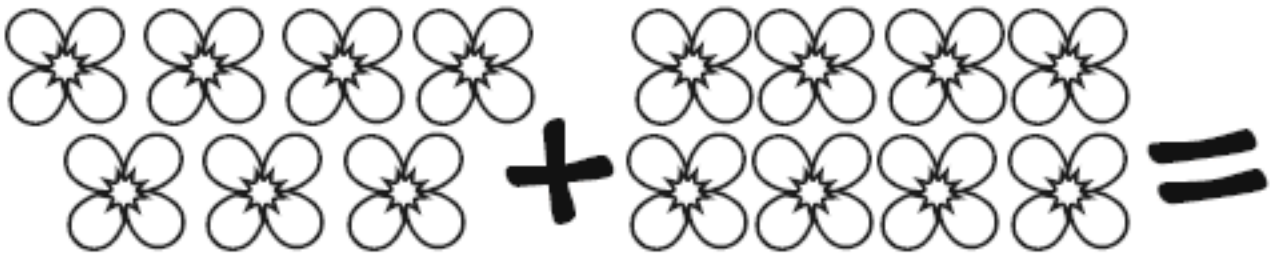

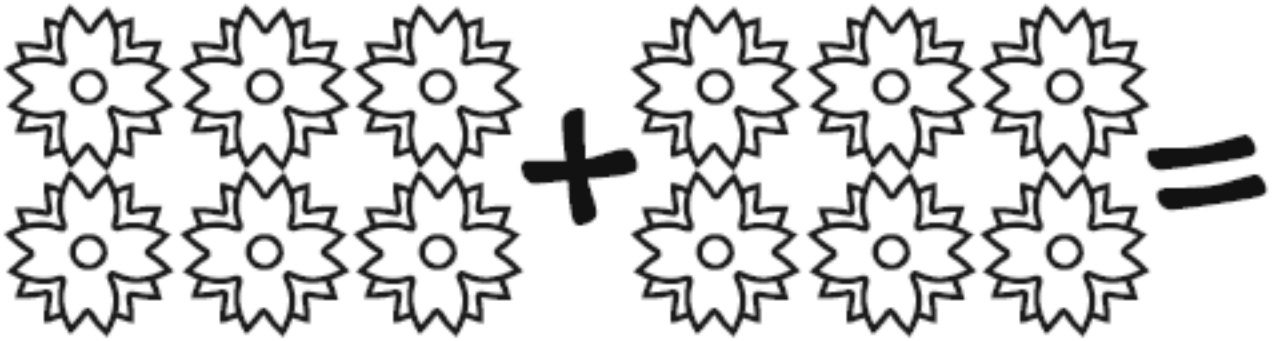

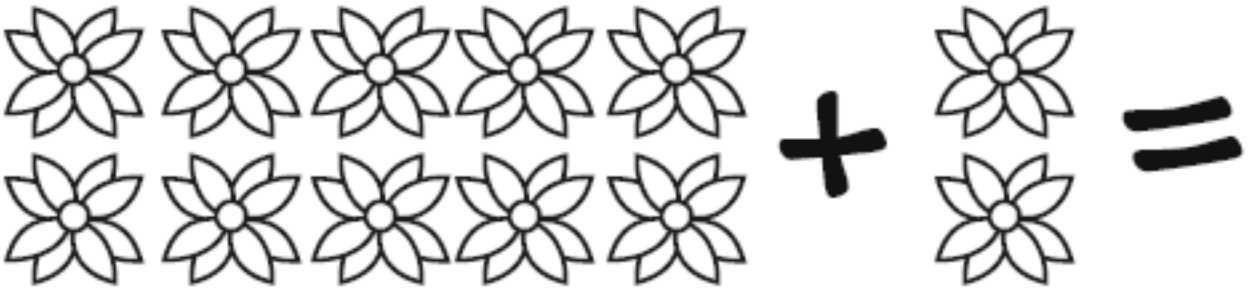

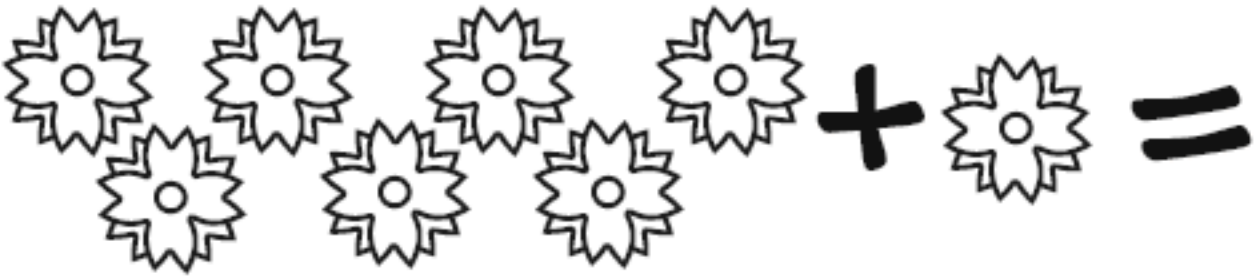

Nombre: _____

Aprender a sumar (3)

Rellena estas sumas según estas reglas:

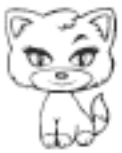 = 1

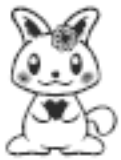 = 2

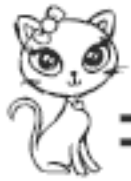 = 3

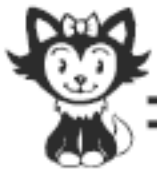 = 4

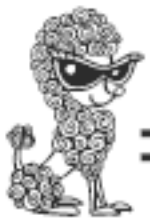 = 5

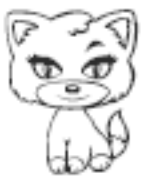 + 4 = 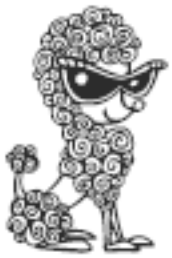

..... + ... = 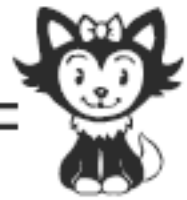

..... + 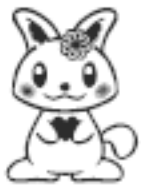 = 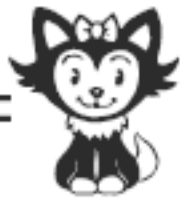

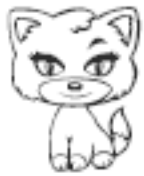 + 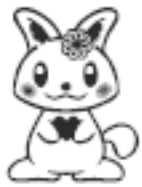 = ...

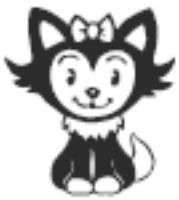 + ... = 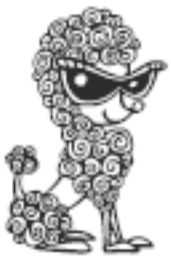

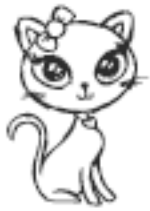 + ... = 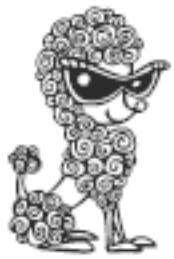

..... + 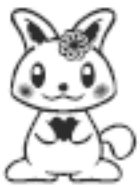 = 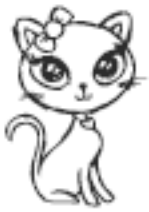

..... + 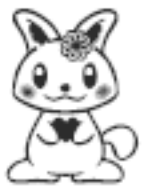 = 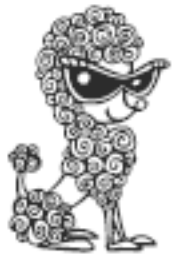

www.edufichas.com